© IXL Learning Name: _____

Maps

1.

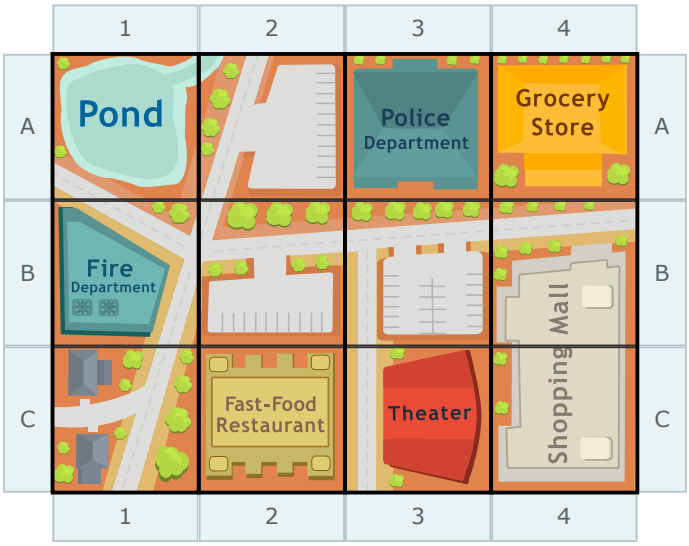

Select column **2**.

2.

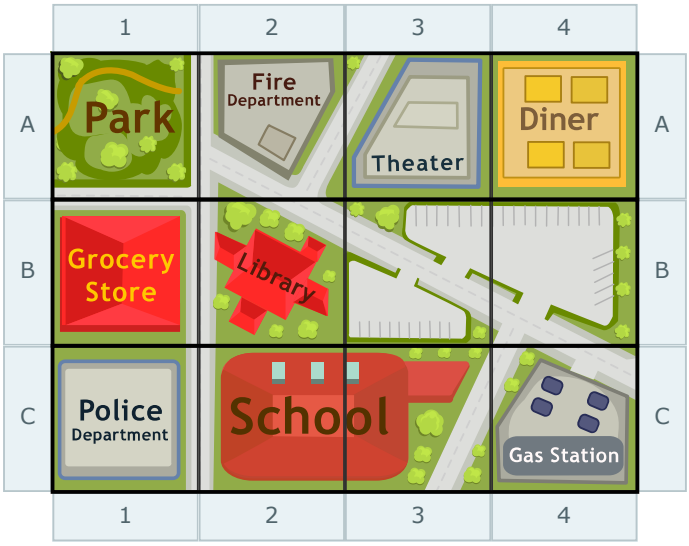

Select row **B**.

3.

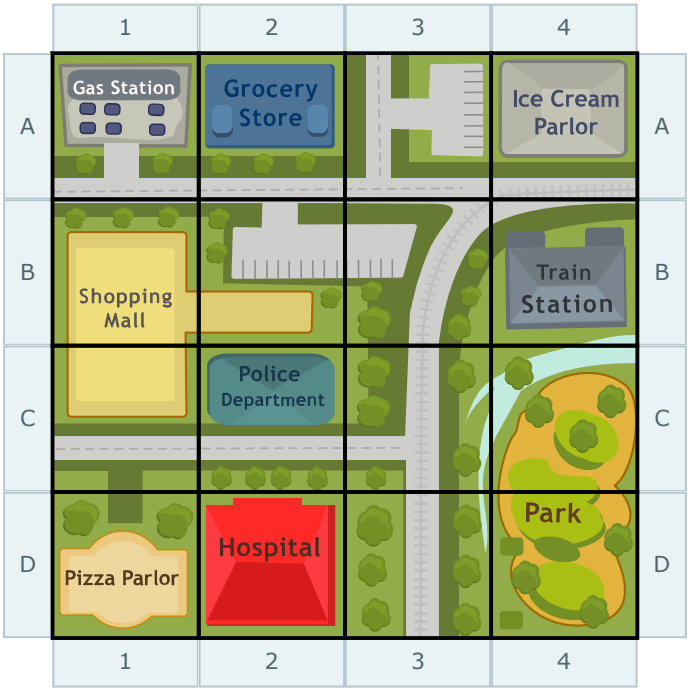

Select square **B2**.

4.

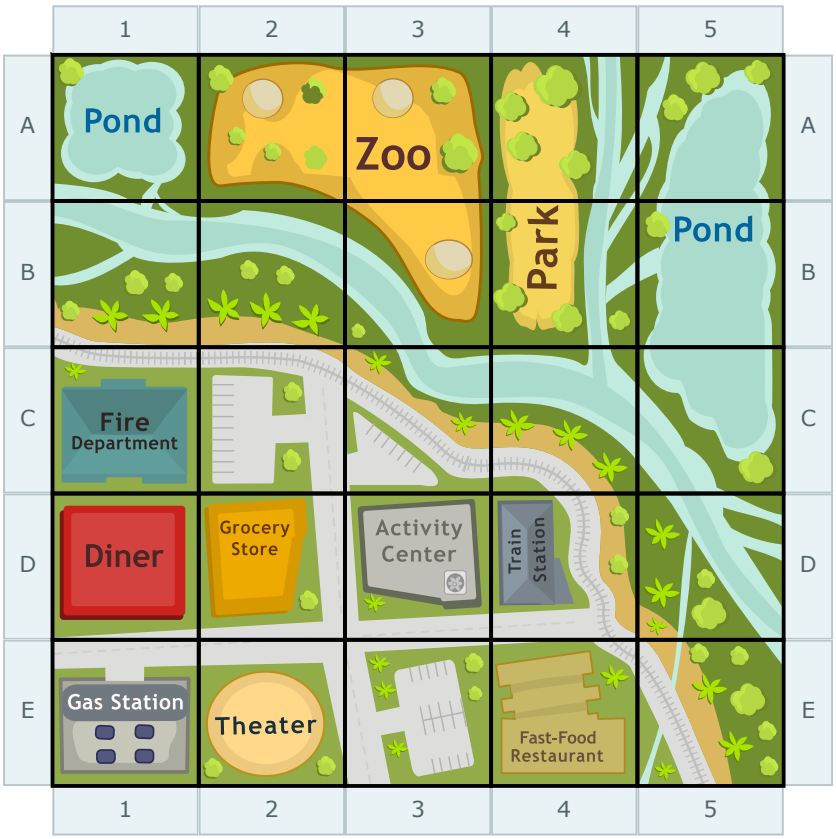

Select square **D3**.

5.

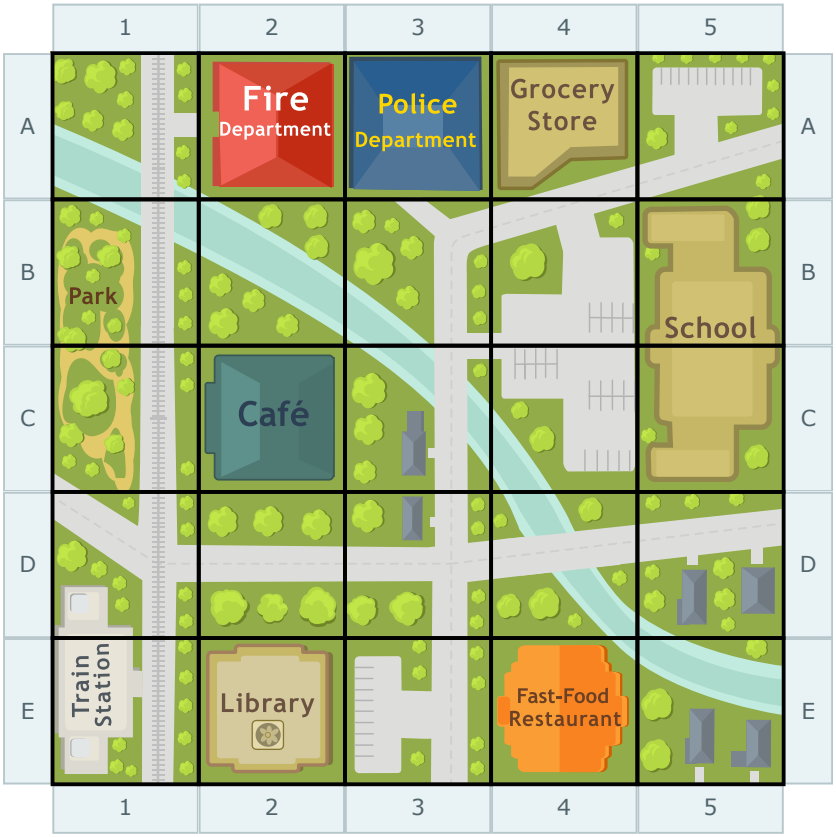

Select square **D4**.

6.

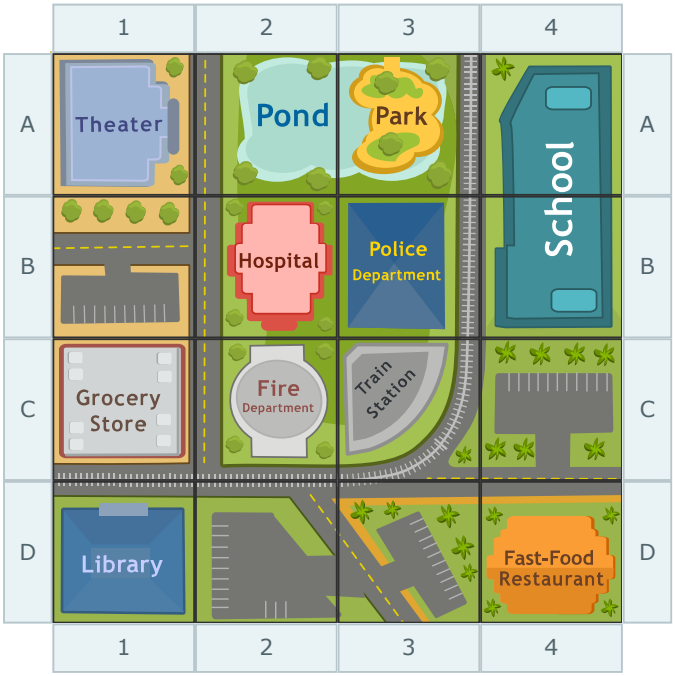

Which is in column 1?

the fast-food restaurant

the hospital

the police department

the theater

7.

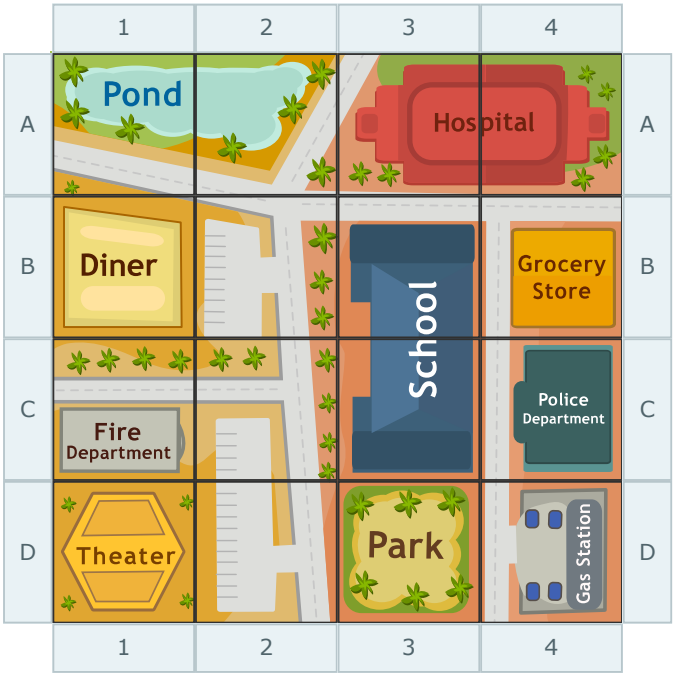

Which is in square B4?

the school

the grocery store

the park

the police department

8.

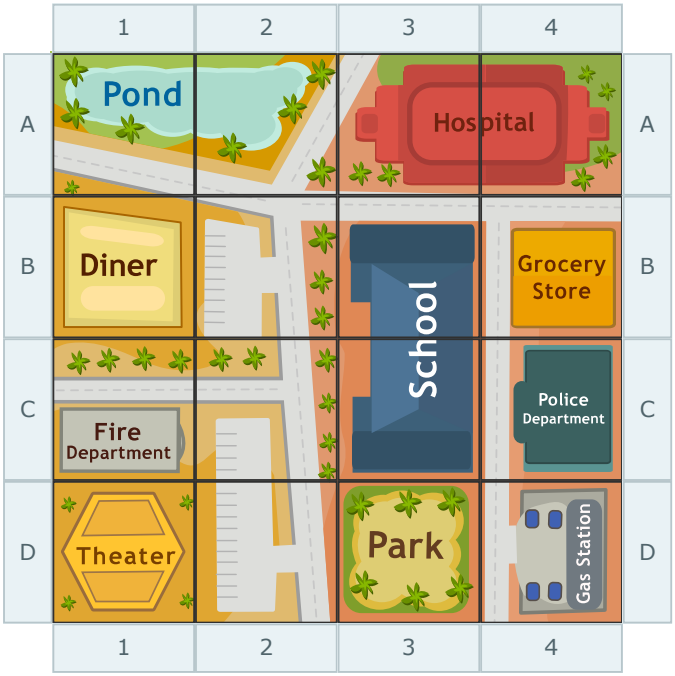

Which is in square D4?

the grocery store

the hospital

the diner

the gas station

9.

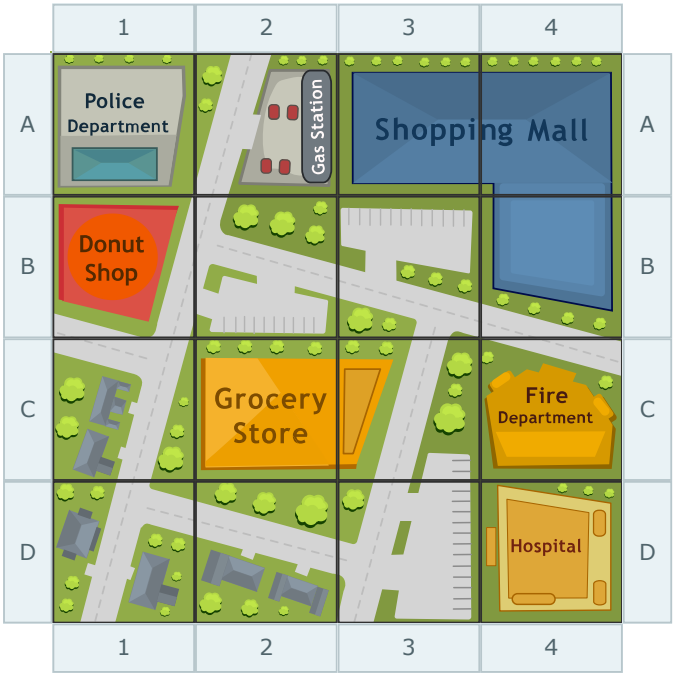

Which is in square C4?

the fire department

the shopping mall

the gas station

the police department

10.

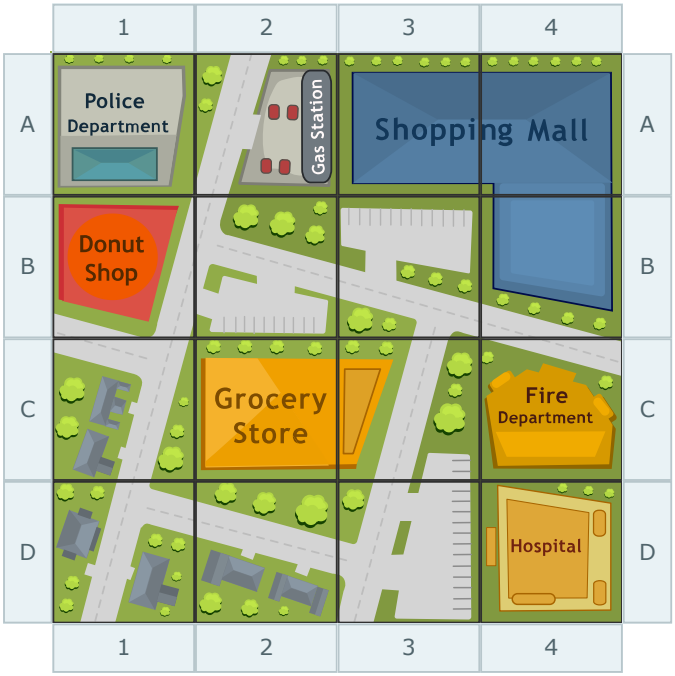

Which is in square B1?

the donut shop

the grocery store

the gas station

the hospital

11.

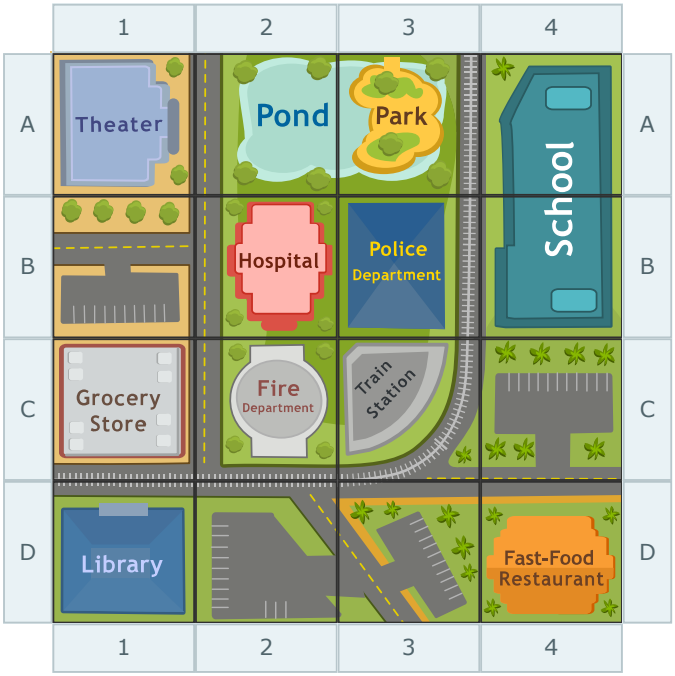

Which is in square B2?

the hospital

the grocery store

the school

the library

12.

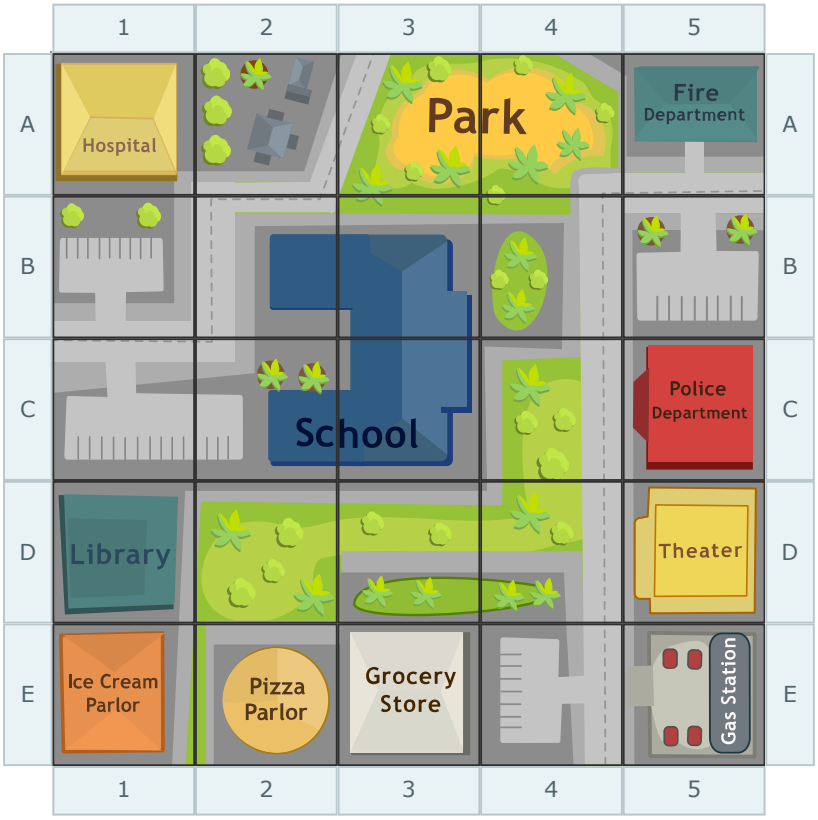

Where is the pizza parlor?

C1

E1

E2

E4

13.

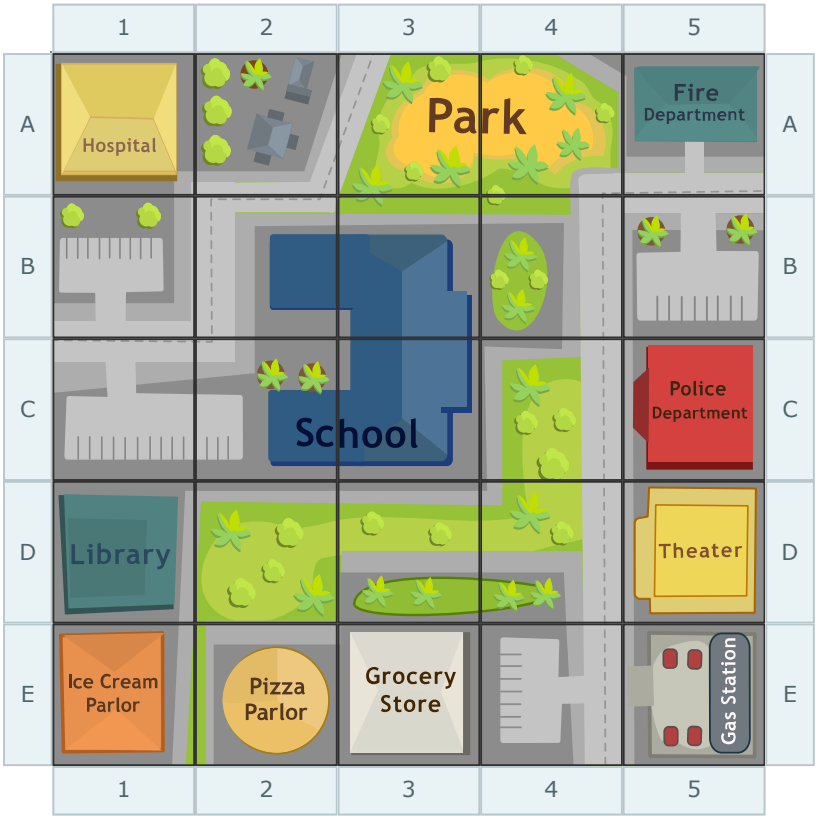

Where is the gas station?

C5

C3

E3

E5

14.

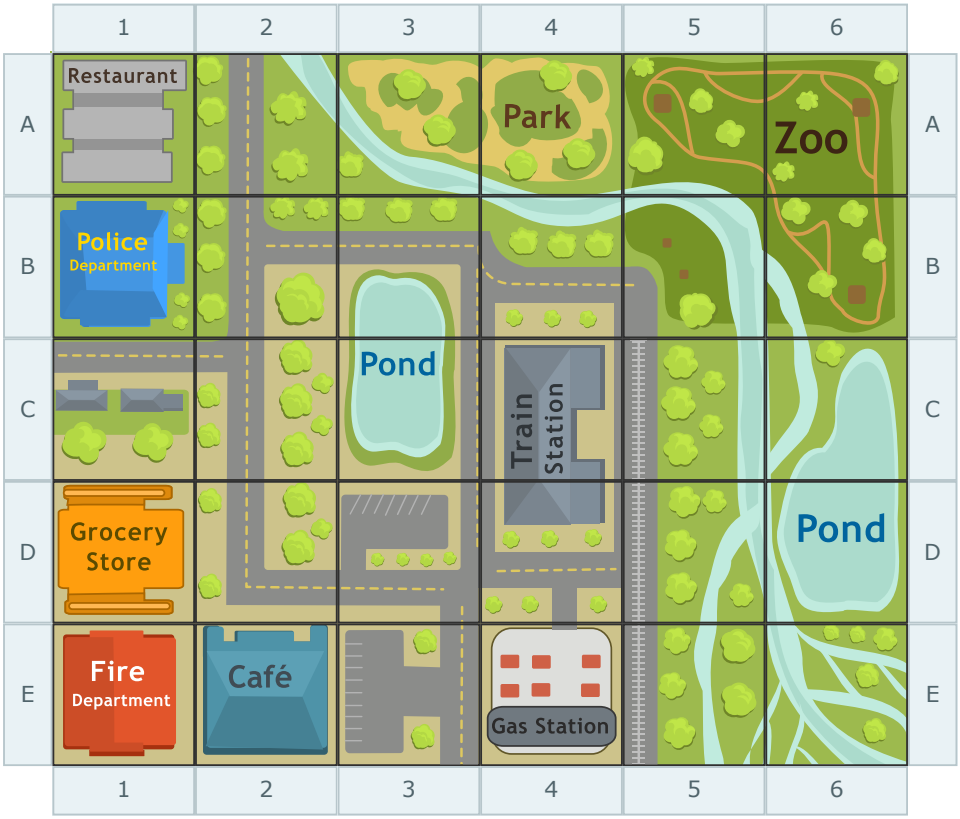

Where is the fire department?

E2

E1

D1

D2

15.

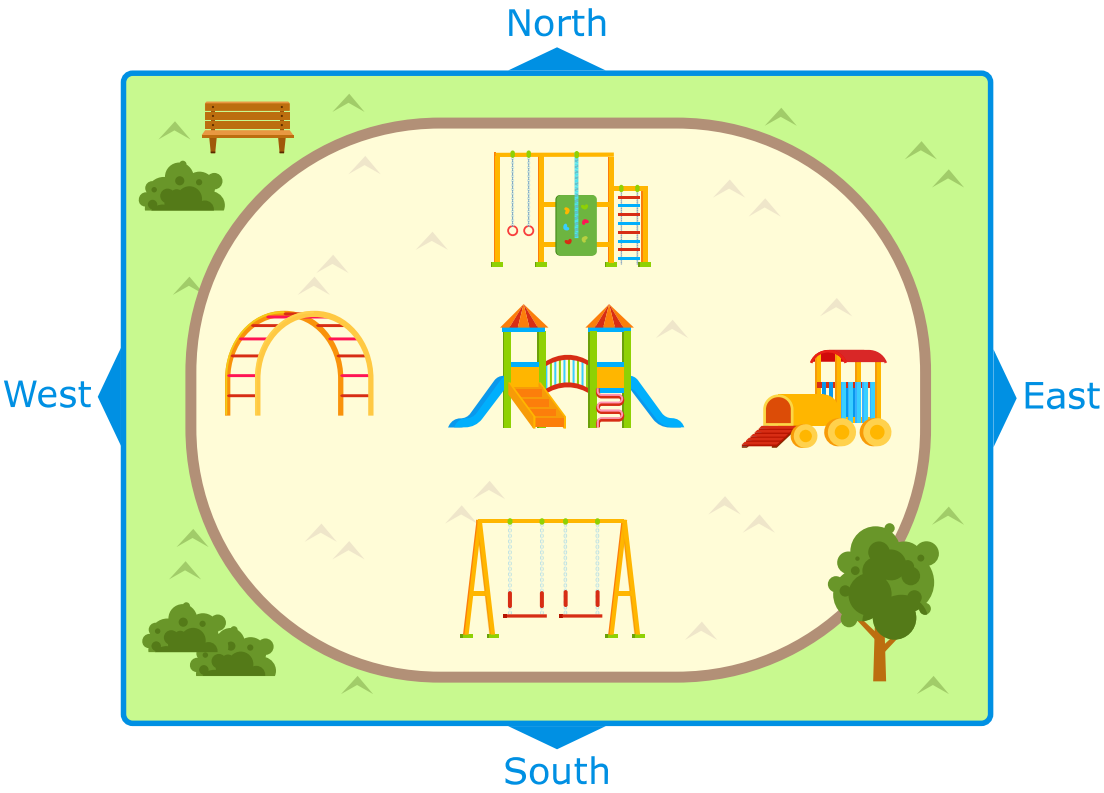

Look at the map. It shows a playground.

What is **west** of the slides 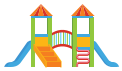 ?

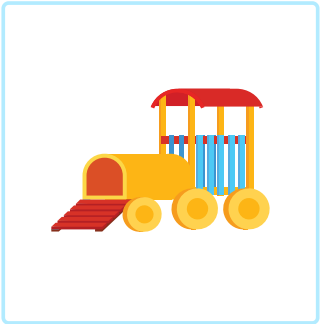

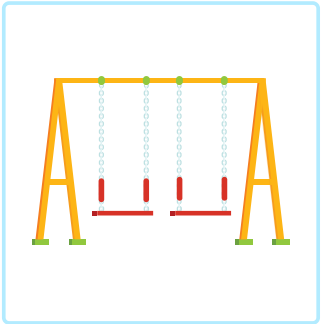

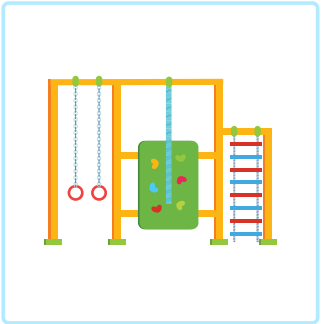

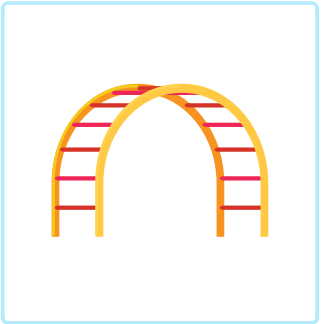

16.

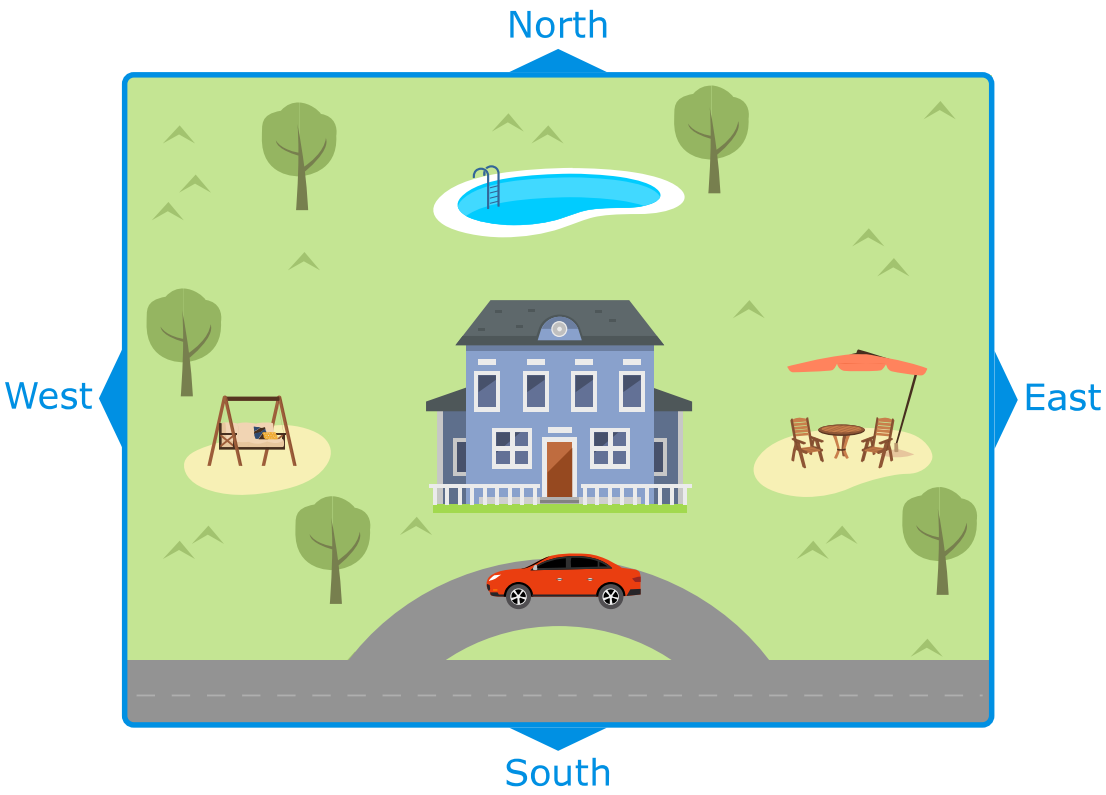

Maps have four directions. North is on the top. South is on the bottom. West is on the left. East is on the right.

Look at the map. It shows a yard.

What is **east** of the house 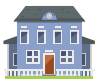 ?

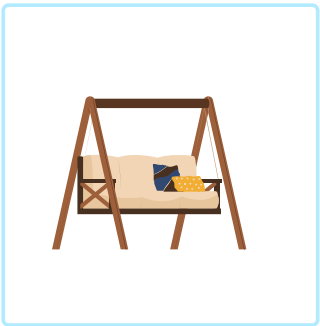

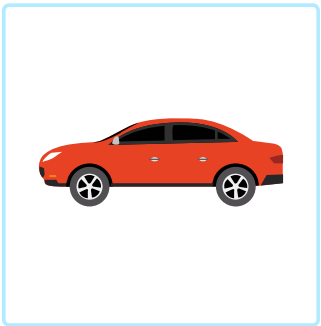

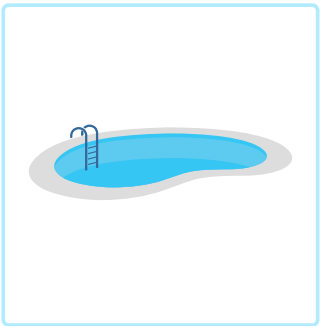

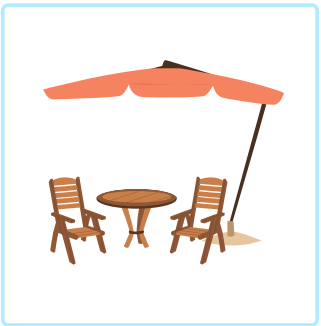

17.

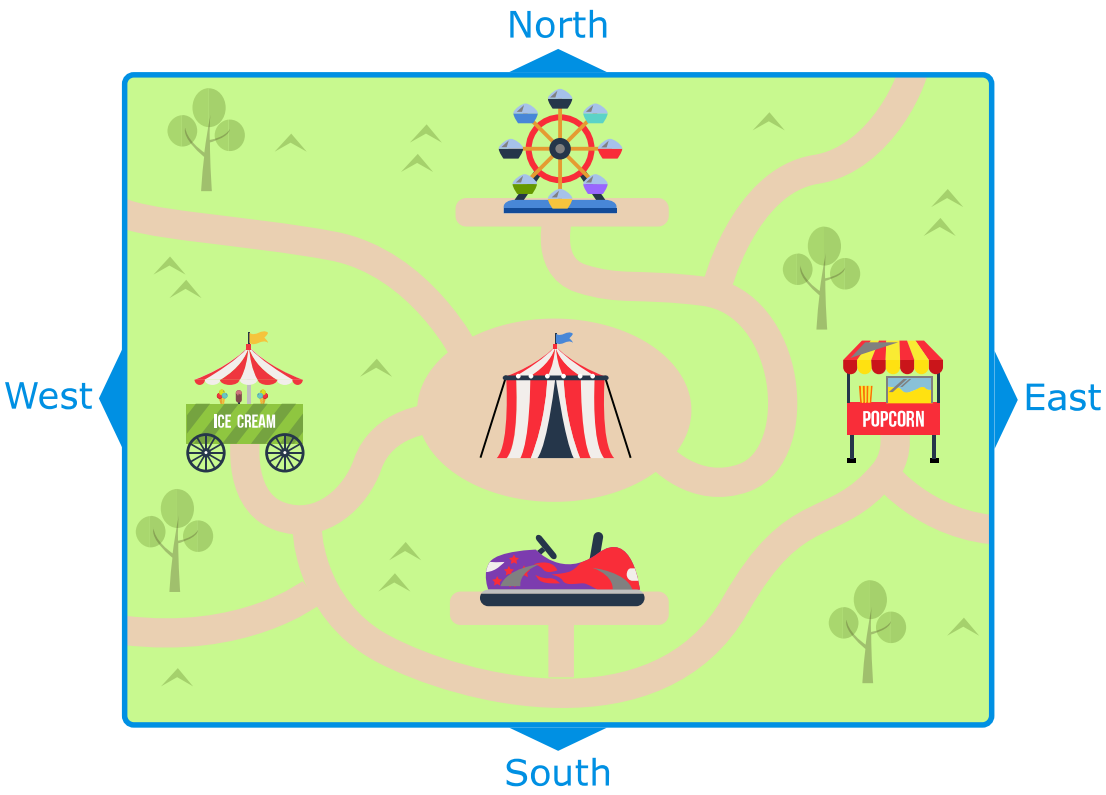

Maps have four directions. North is on the top. South is on the bottom. West is on the left. East is on the right.

Look at the map. It shows an amusement park.

What is **west** of the tent 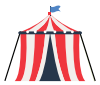 ?

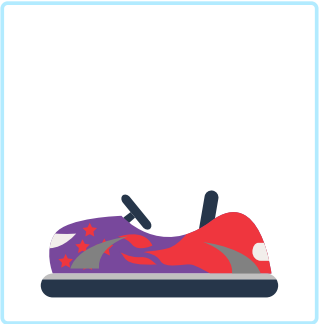

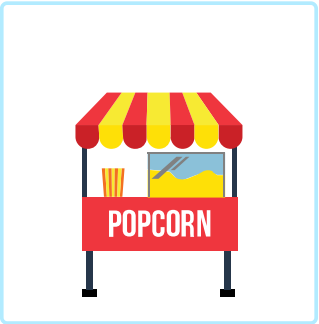

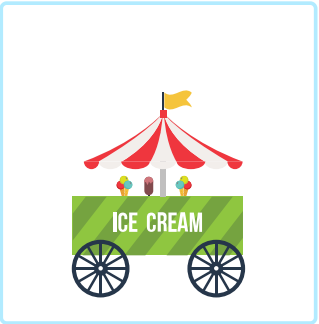

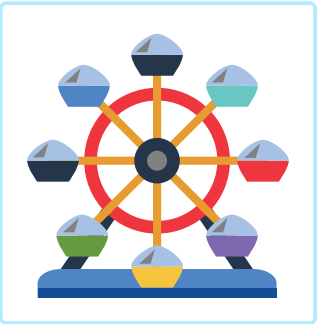

18.

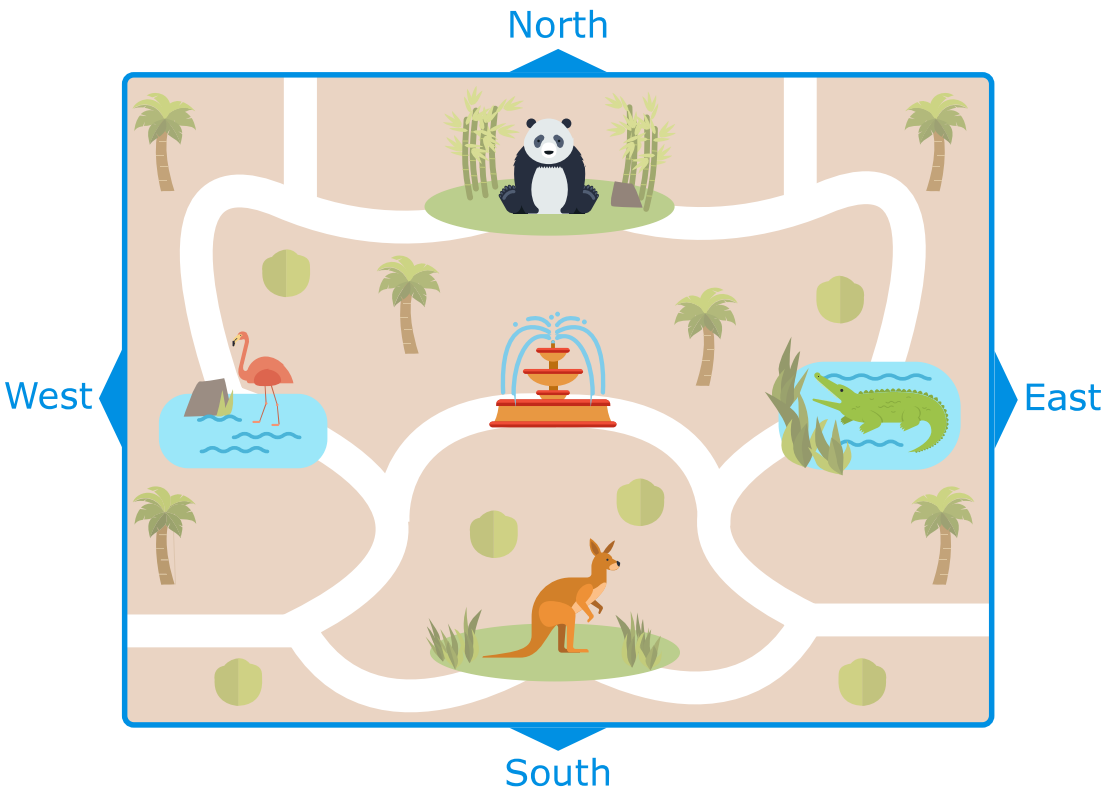

Maps have four directions. North is on the top. South is on the bottom. West is on the left. East is on the right.

Look at the map. It shows a zoo.

What is **south** of the fountain 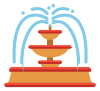 ?

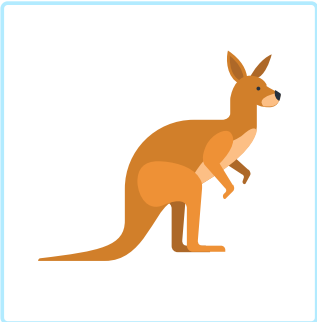

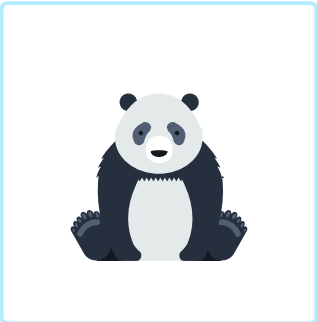

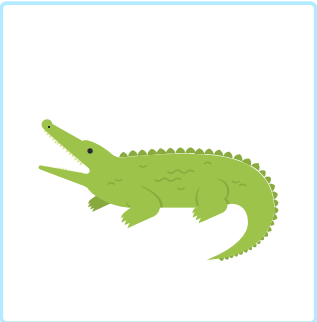

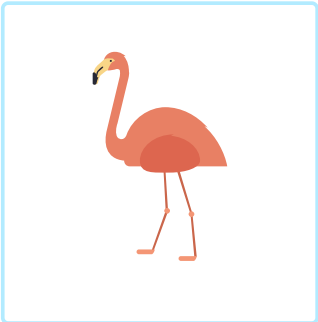

19.

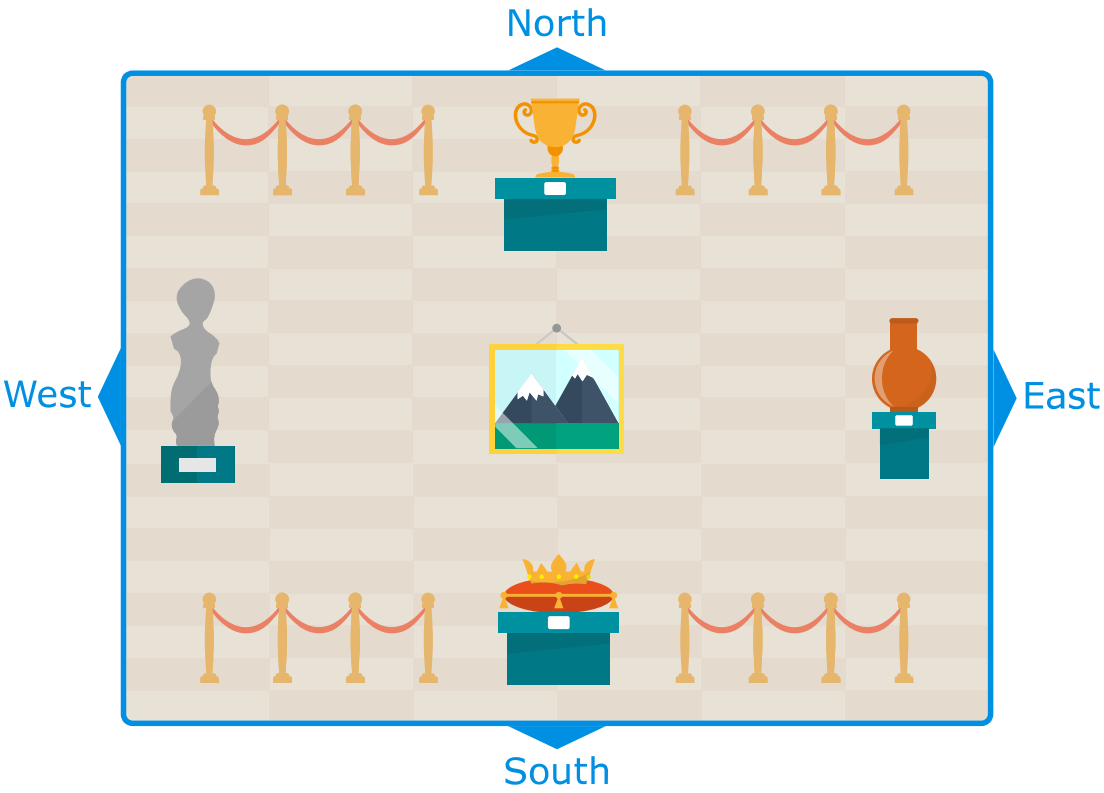

Look at the map. It shows a museum.

What is **north** of the painting 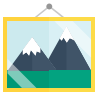 ?

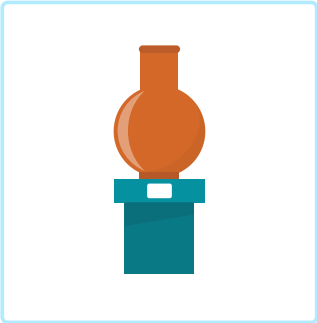

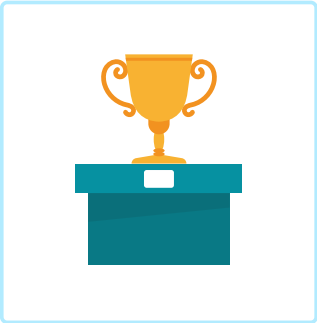

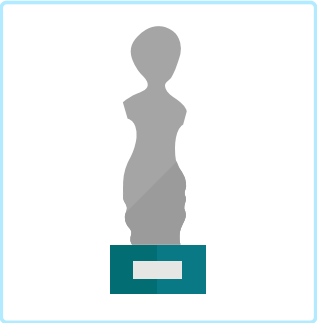

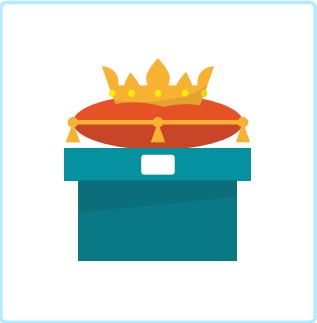

20.

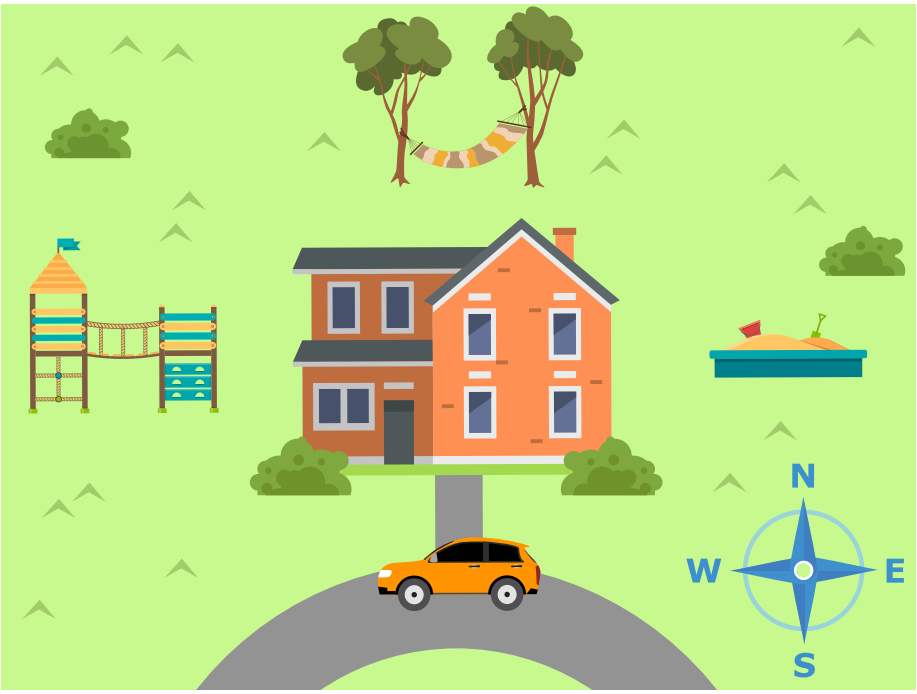

Look at the map. It shows a yard.

What is **south** of the house 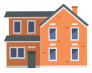 ?

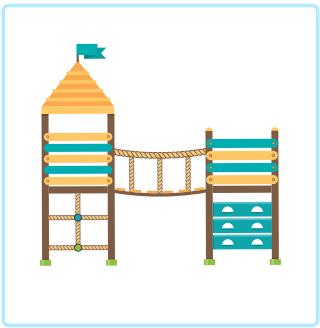

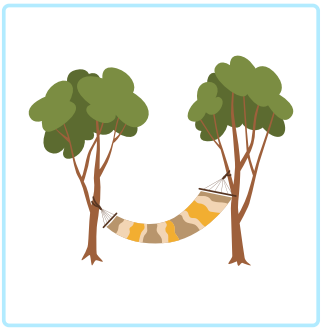

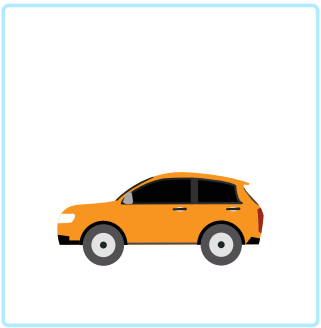

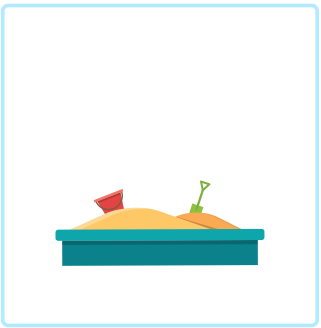

21.

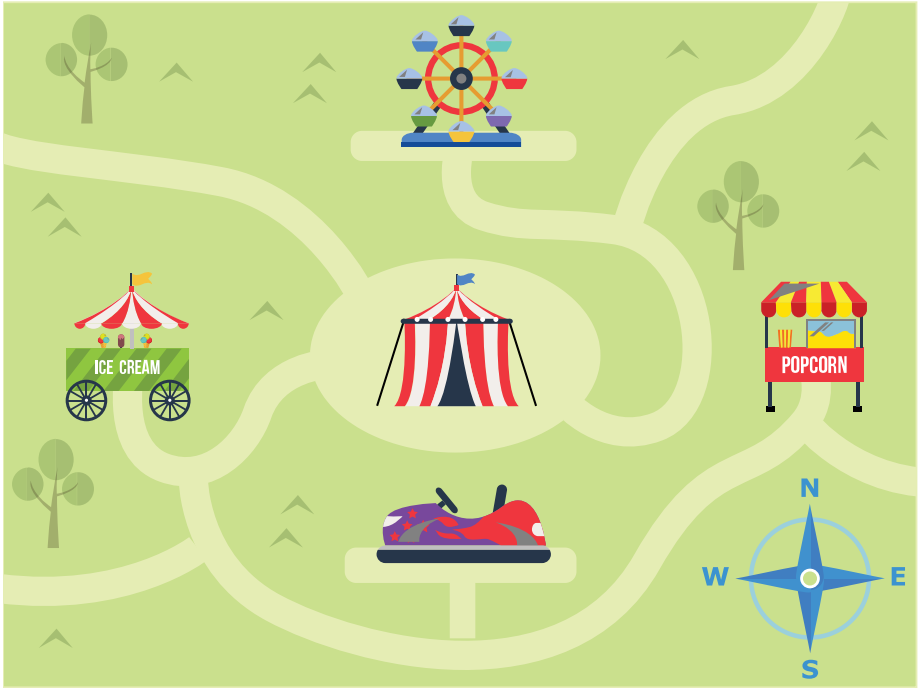

Look at the map. It shows an amusement park.

What is **east** of the tent 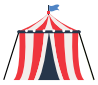 ?

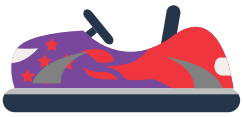

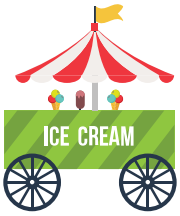

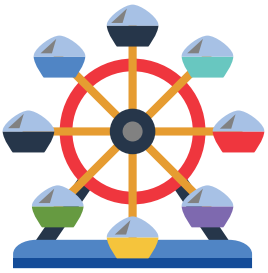

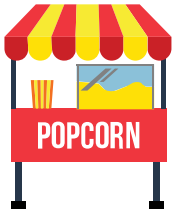

22. Maps use a **compass rose** to help you find the four directions. Each arrow points to a different direction.

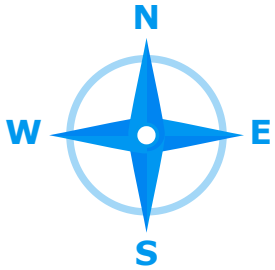

Look at the map. It shows a town.

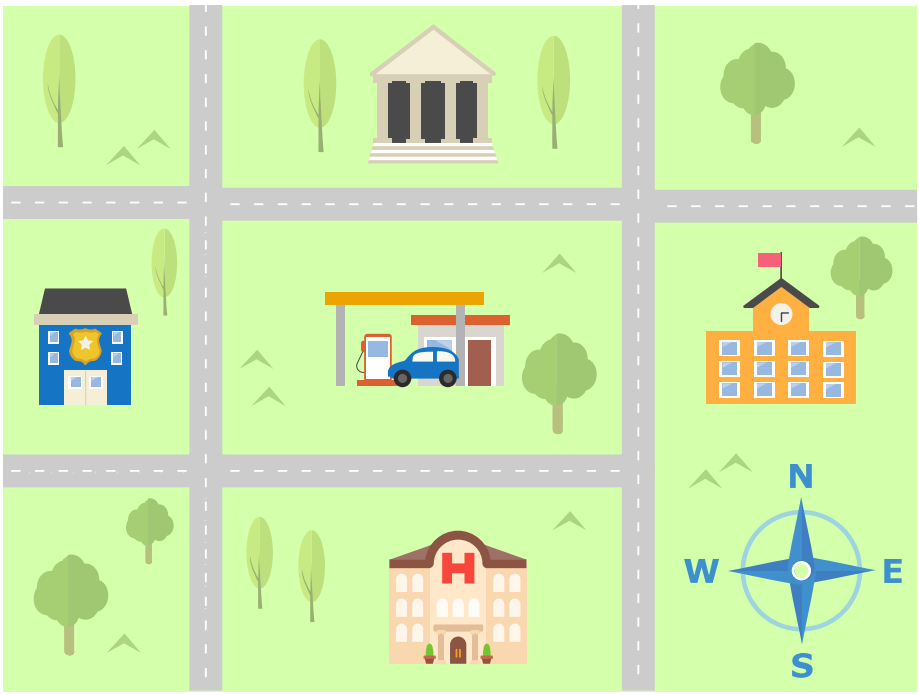

What is **west** of the gas station 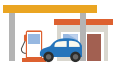 ?

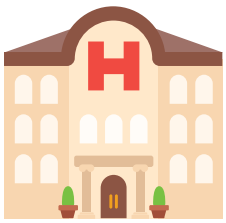

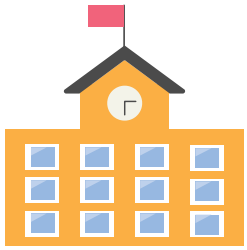

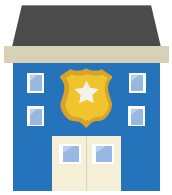

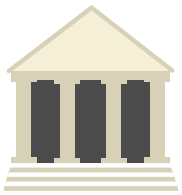

23. Maps use a **compass rose** to help you find the four directions. Each arrow points to a different direction.

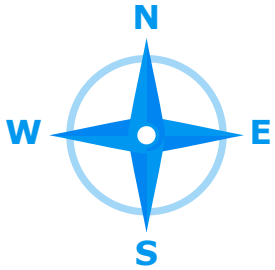

Look at the map. It shows a zoo.

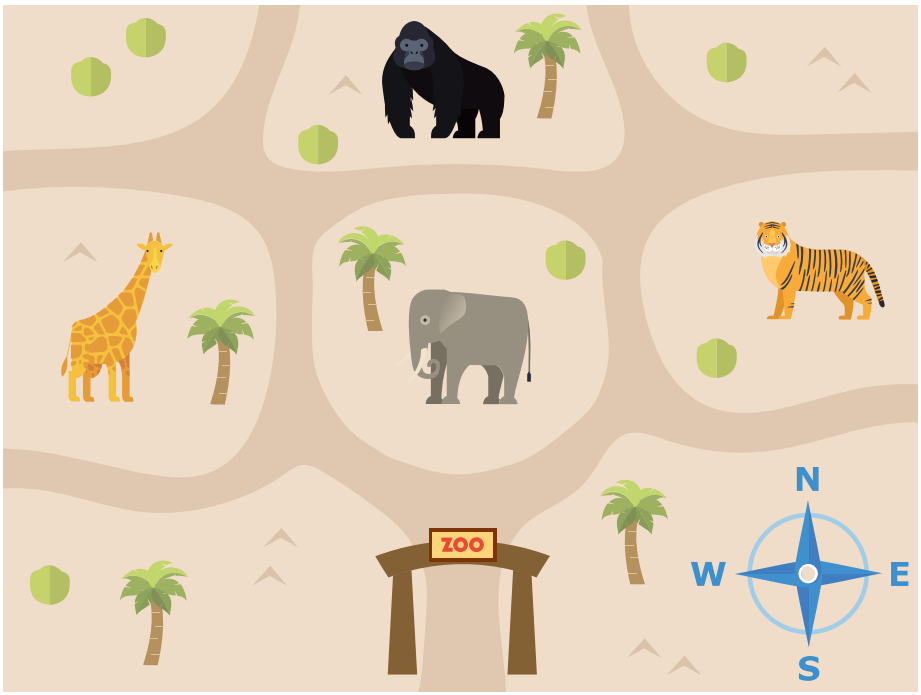

What is **south** of the elephant 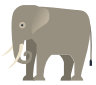 ?

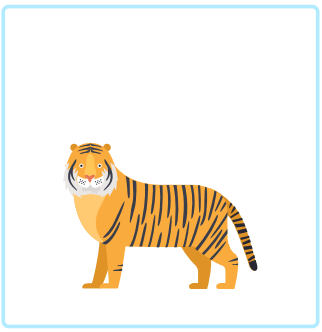

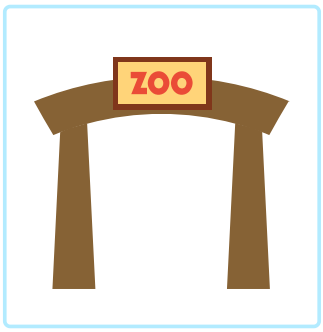

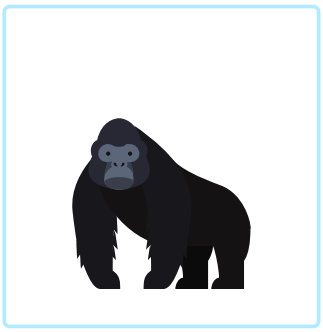

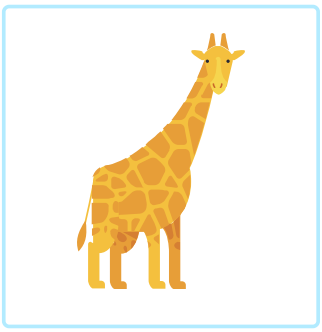

24. Maps use a **compass rose** to help you find the four directions. Each arrow points to a different direction.

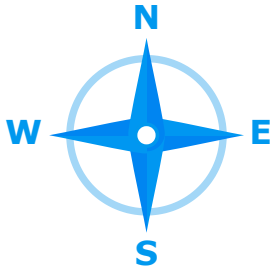

Look at the map. It shows a campground.

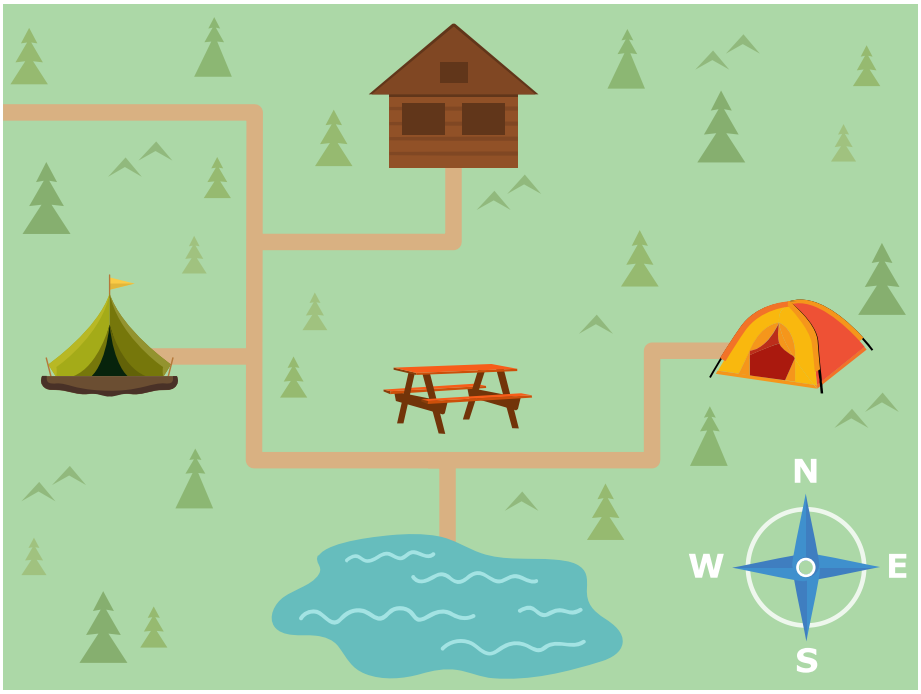

What is **north** of the picnic table 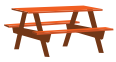 ?

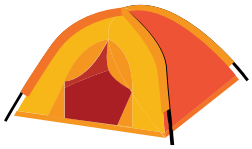

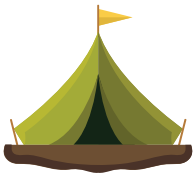

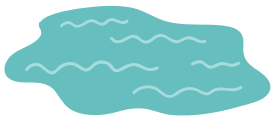

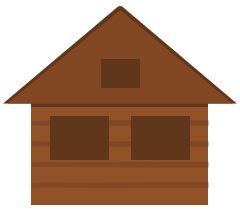

25.

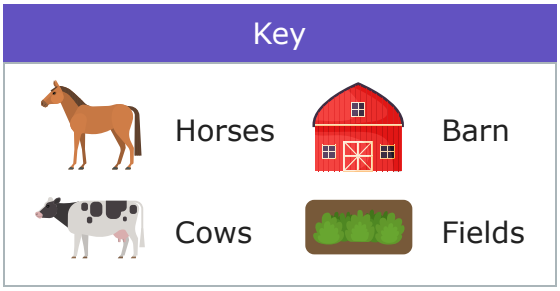

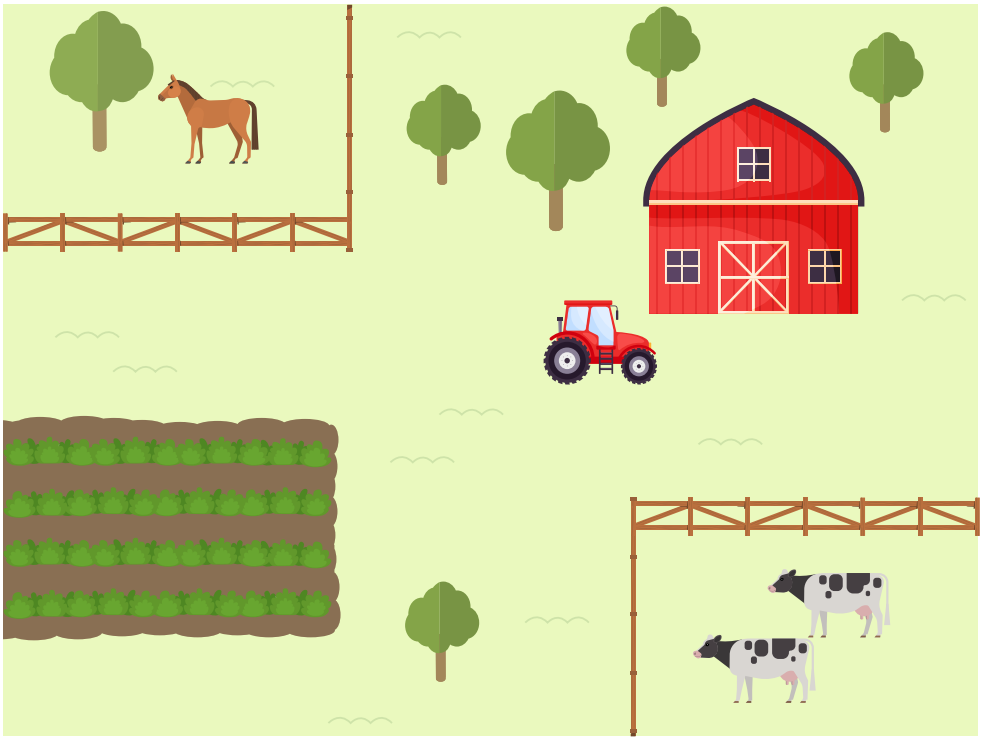

Here is a map of a farm. Use the key to read the map.

Which of these is on the map?

horses

goats

26. Here is the key for a map of a mall.

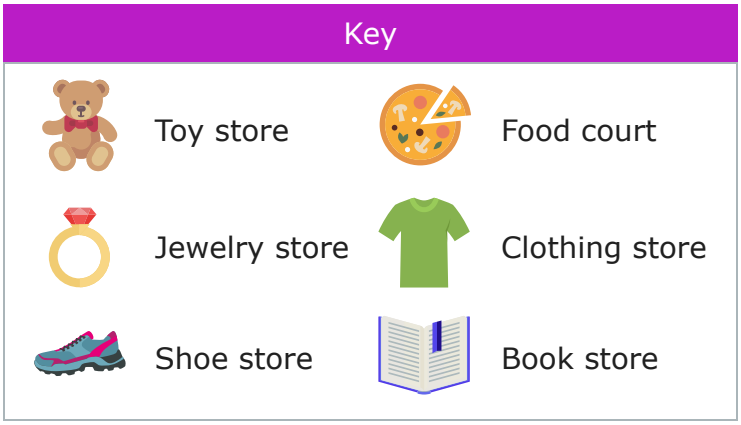

Find the **toy store** on the map.

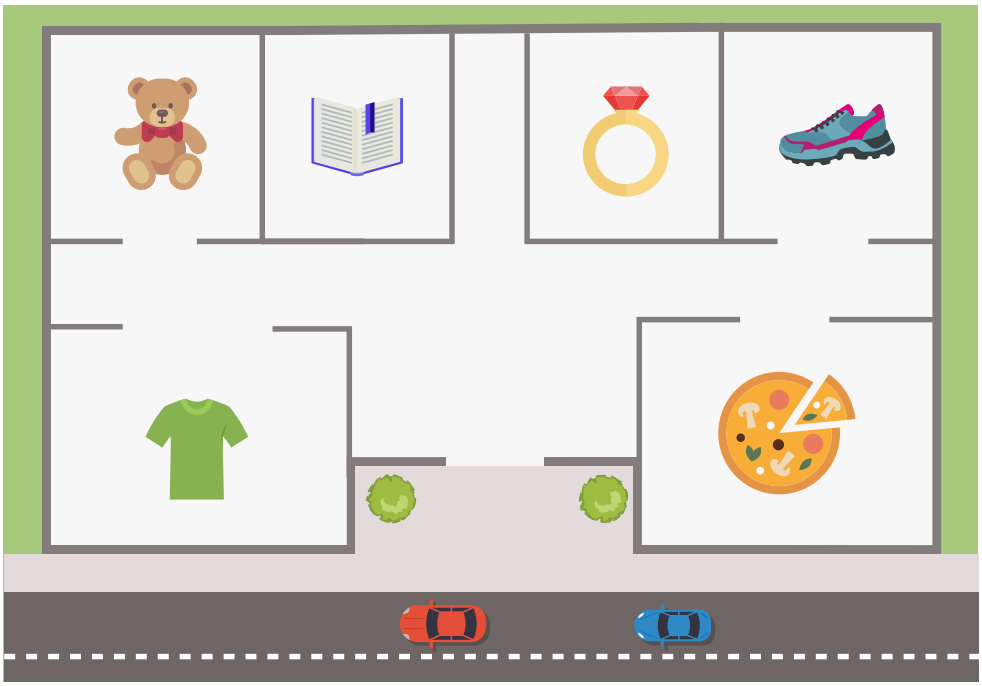

27. Here is the key for a map of a bedroom.

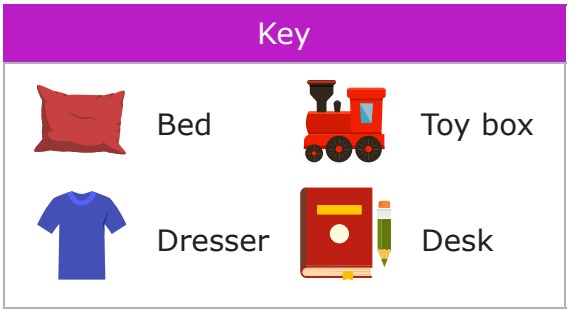

Find the **bed** on the map.

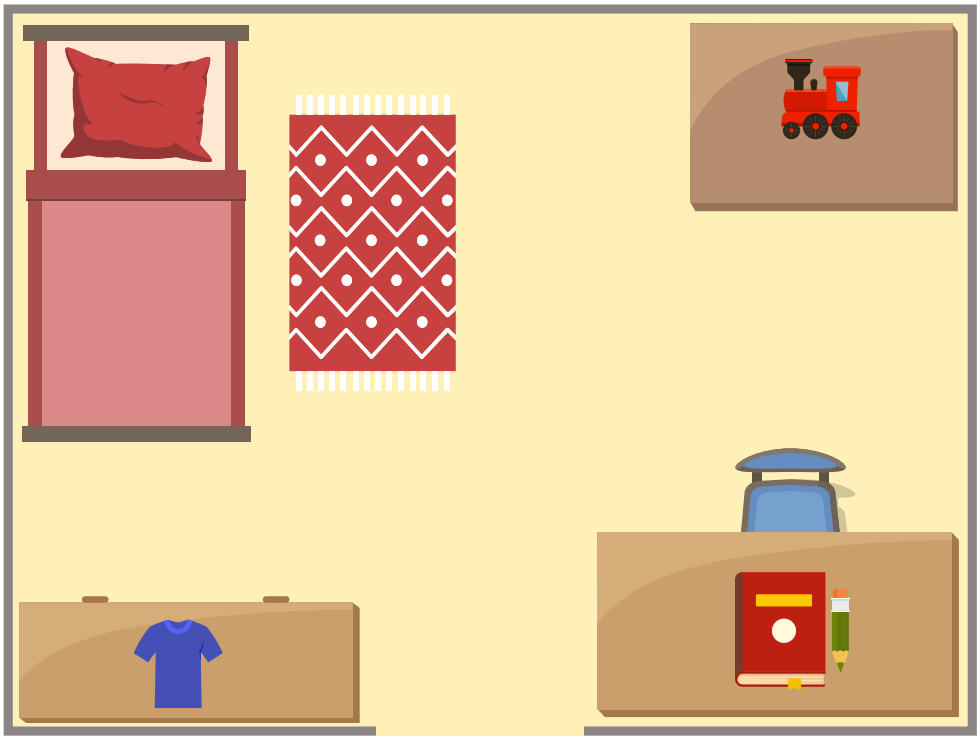

28. Here is the key for a map of a garden.

Key			
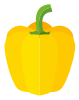	Peppers	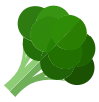	Broccoli
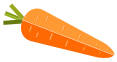	Carrots	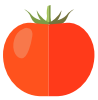	Tomatoes

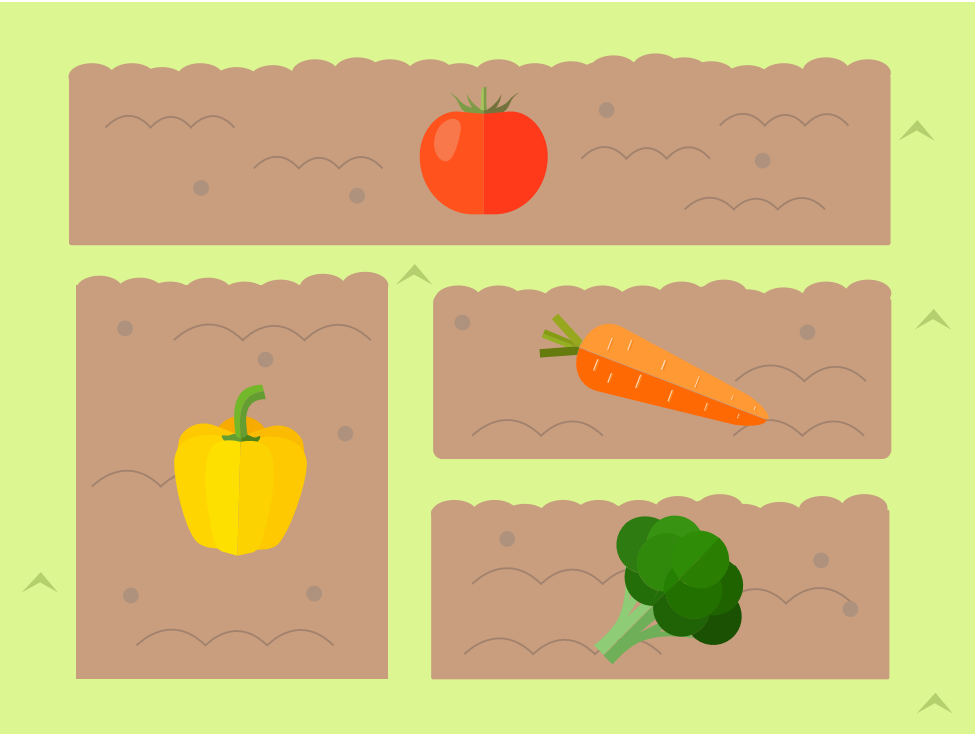

Find the **carrots** on the map.

29. Here is the key for a map of a town.

Key			
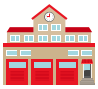	Fire station	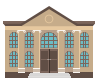	Bank
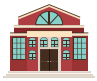	Library	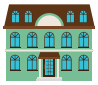	Apartments

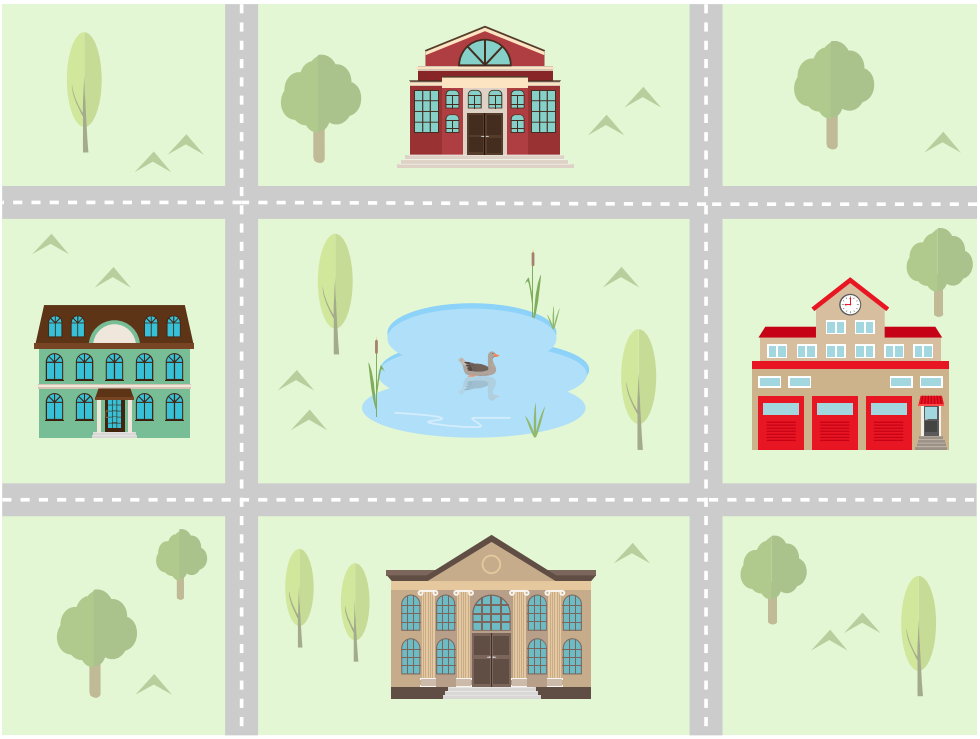

Find the **fire station** on the map.

30. Here is the key for a map of a playground.

Key			
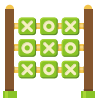	Tic-tac-toe board	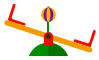	Seesaw
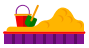	Sandbox	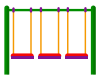	Swings

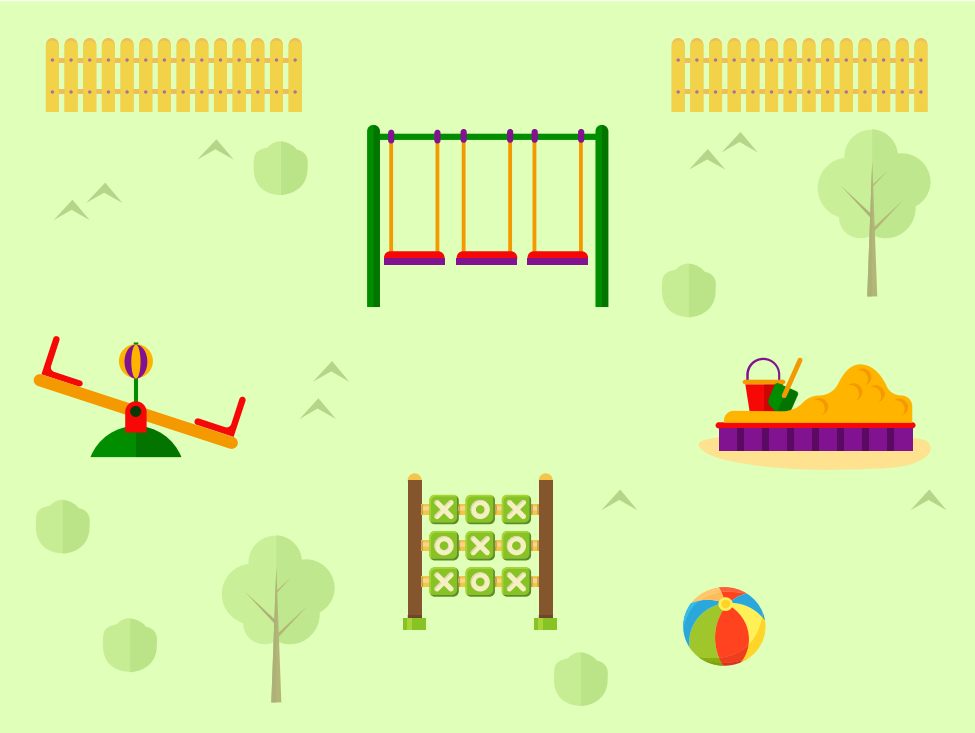

Find the **sandbox** on the map.

31. Here is the key for a map of a grocery store.

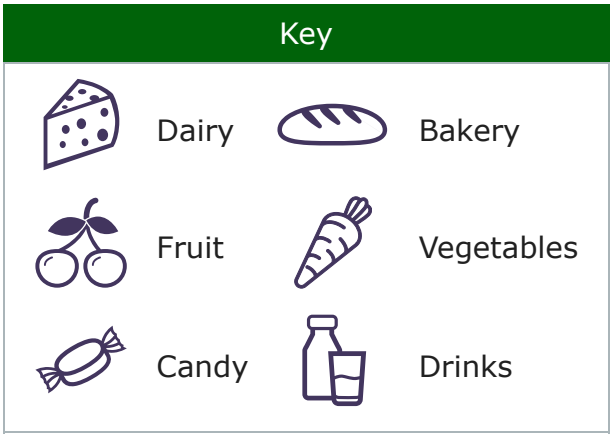

Find the **dairy** section on the map.

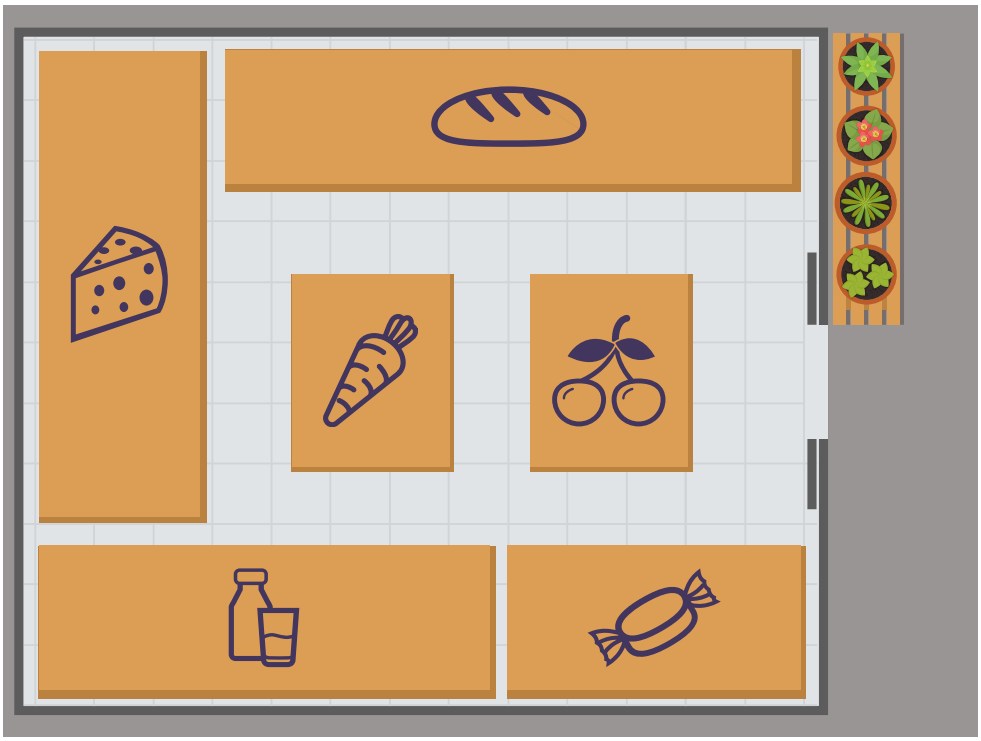

32.

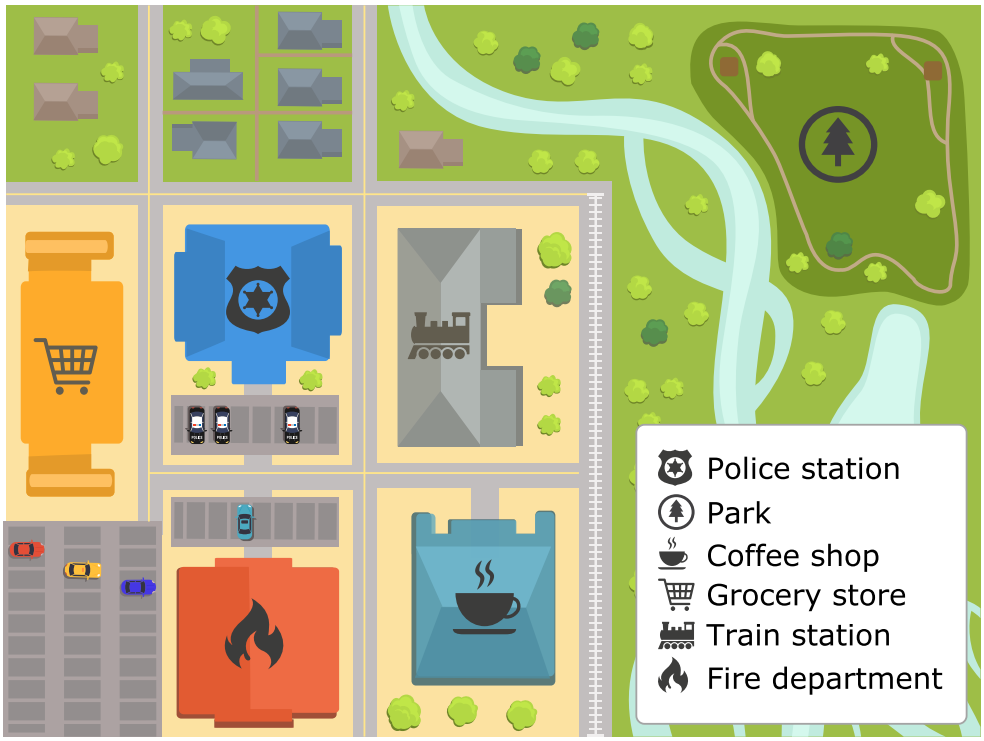

Here is a map with a key. Use the key to find the **police station** on the map.

33.

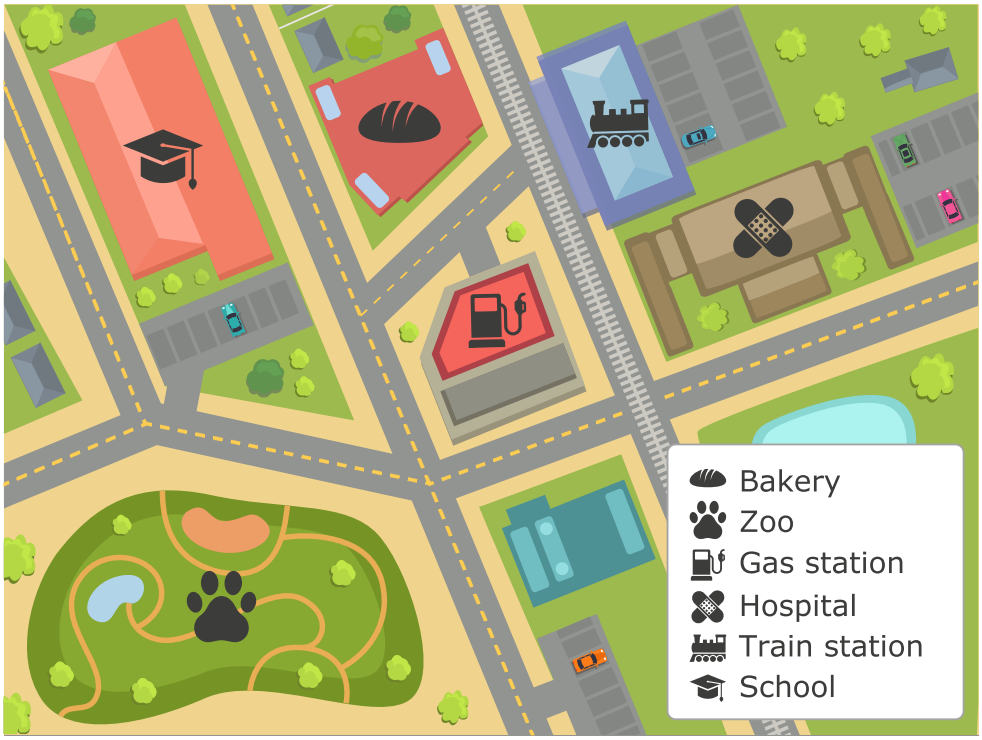

Here is a map with a key. Use the key to find the **school** on the map.

34.

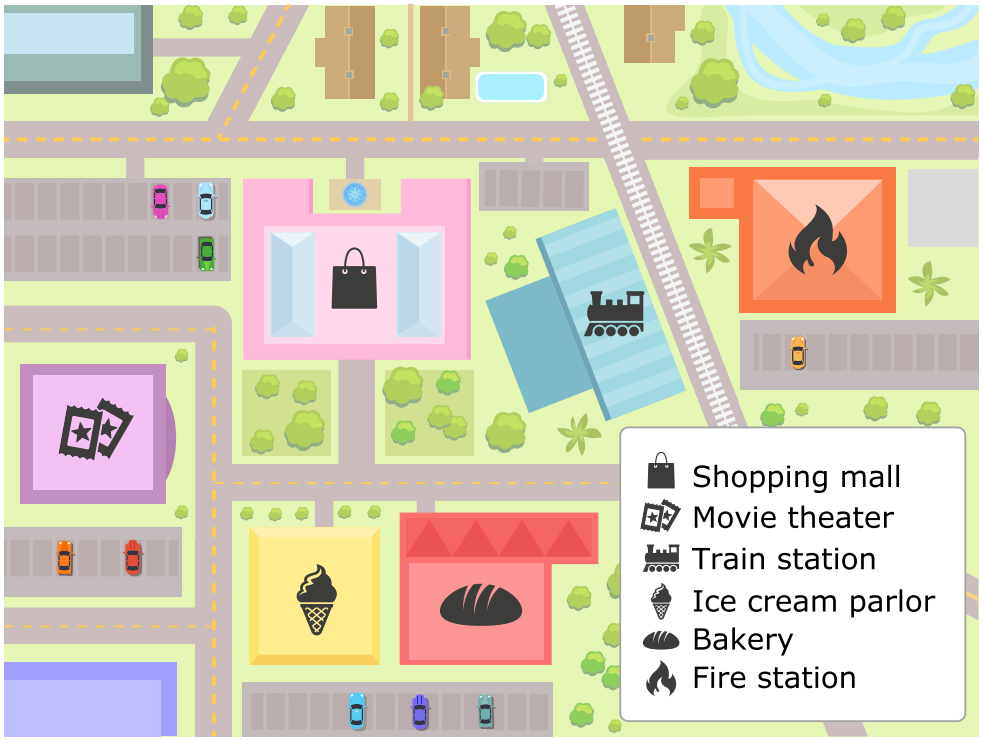

Here is a map with a key. Use the key to find the **movie theater** on the map.