Elapsed time - forwards and backwards (half hours)

Grade 2 Time Worksheet

Draw the clock hands to show the time it was or will be.

1.

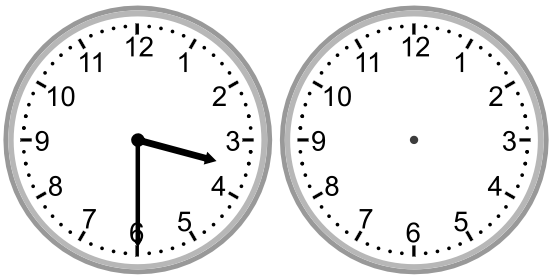

What time will it be in 1 hour 30 minutes?

2.

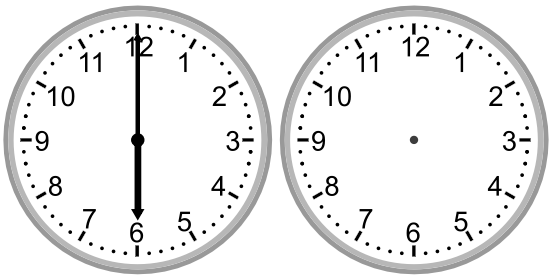

What time was it 2 hours ago?

3.

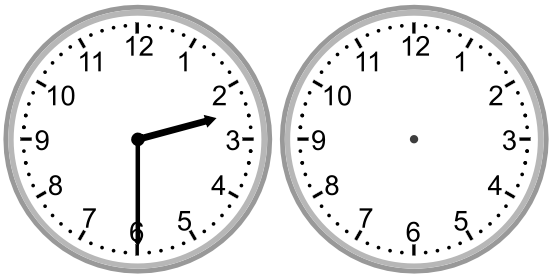

What time will it be in 2 hours 30 minutes?

4.

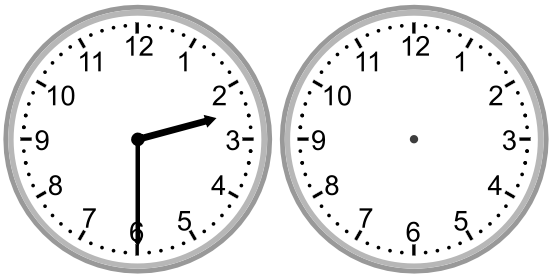

What time will it be in 4 hours?

5.

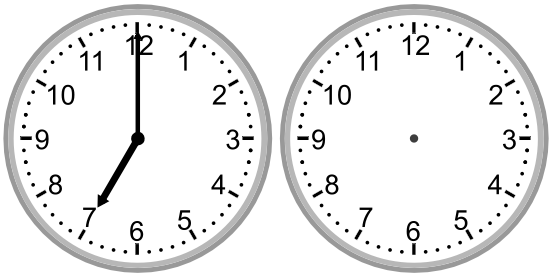

What time will it be in 2 hours 30 minutes?

6.

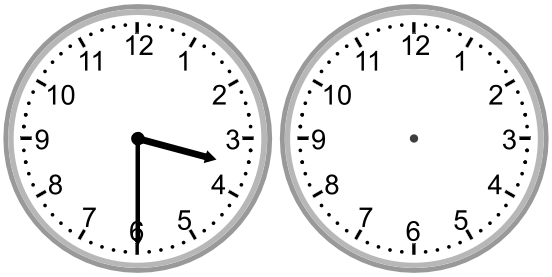

What time was it 4 hours 30 minutes ago?

© www.k5learning.com

Elapsed time - forwards and backwards (half hours)

Grade 2 Time Worksheet

Answers:

1.

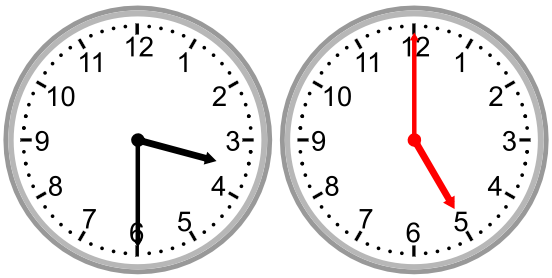

What time will it be in 1 hour 30 minutes?

2.

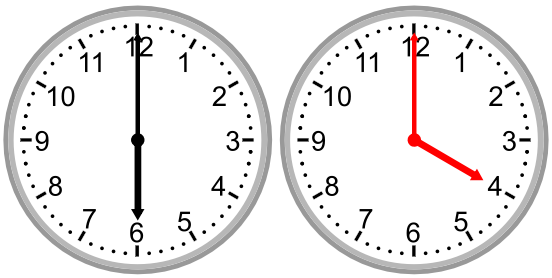

What time was it 2 hours ago?

3.

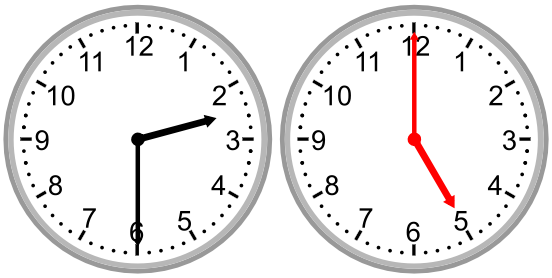

What time will it be in 2 hours 30 minutes?

4.

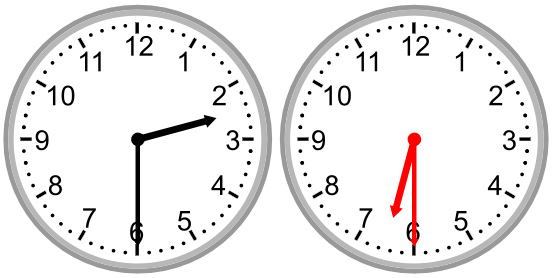

What time will it be in 4 hours?

5.

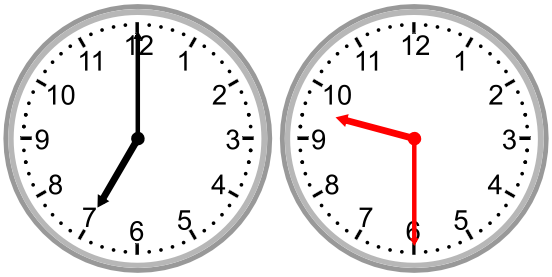

What time will it be in 2 hours 30 minutes?

6.

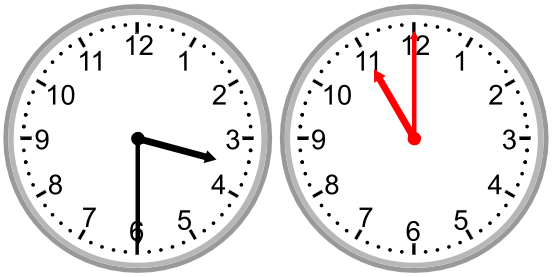

What time was it 4 hours 30 minutes ago?

© www.k5learning.com

Elapsed time - forwards and backwards (half hours)

Grade 2 Time Worksheet

Draw the clock hands to show the time it was or will be.

1.

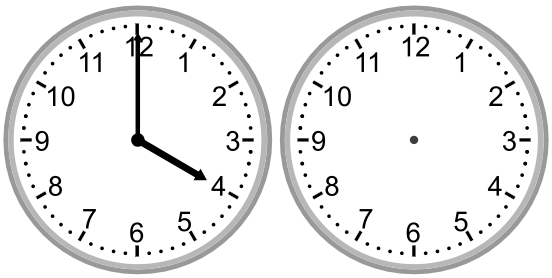

What time will it be in 5 hours 30 minutes?

2.

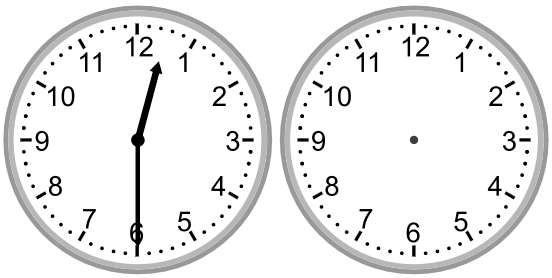

What time was it 4 hours ago?

3.

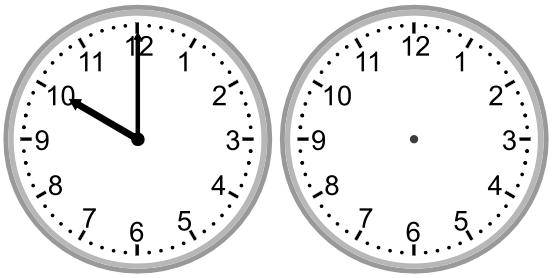

What time will it be in 3 hours?

4.

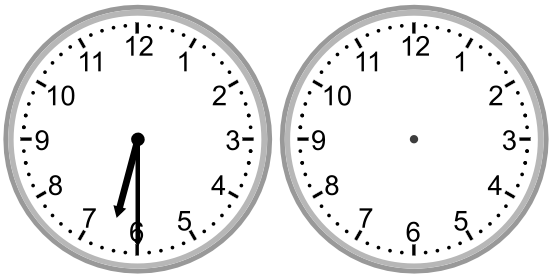

What time will it be in 5 hours 30 minutes?

5.

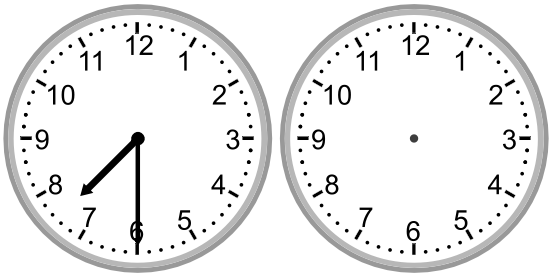

What time was it 1 hour ago?

6.

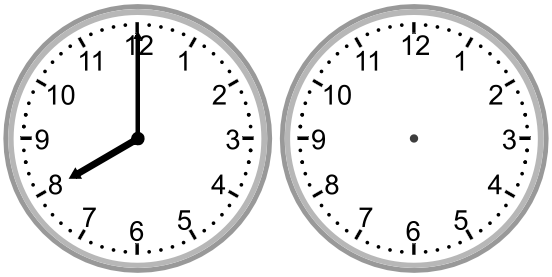

What time was it 4 hours 30 minutes ago?

© www.k5learning.com

Elapsed time - forwards and backwards (half hours)

Grade 2 Time Worksheet

Answers:

1.

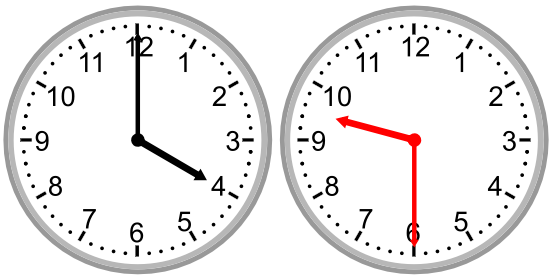

What time will it be in 5 hours 30 minutes?

2.

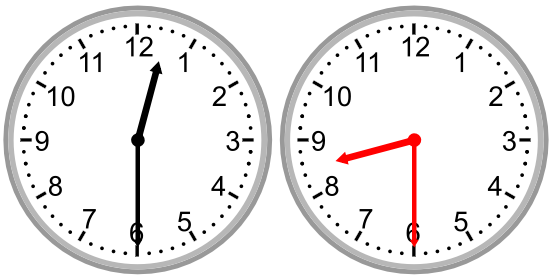

What time was it 4 hours ago?

3.

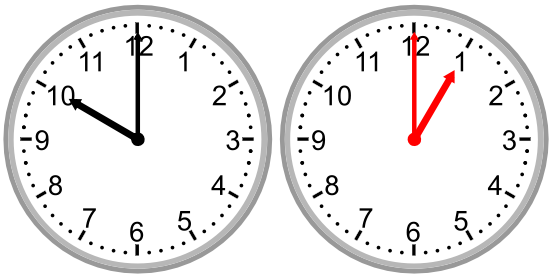

What time will it be in 3 hours?

4.

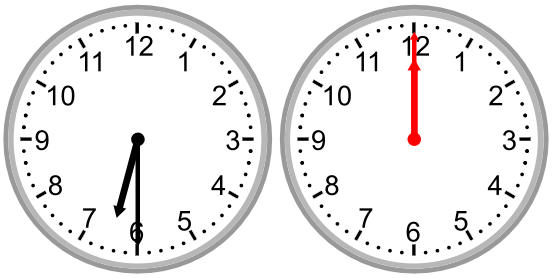

What time will it be in 5 hours 30 minutes?

5.

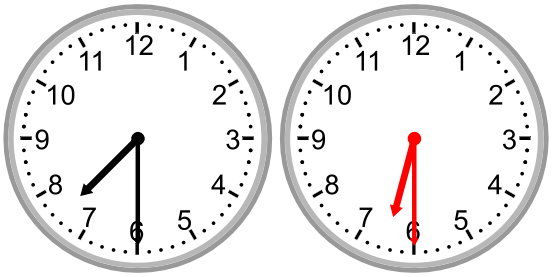

What time was it 1 hour ago?

6.

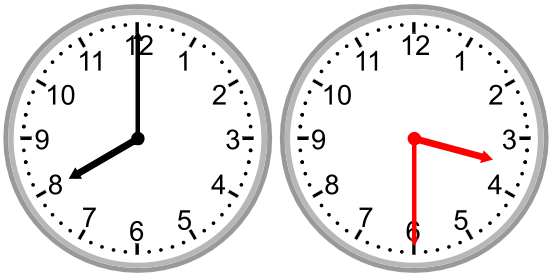

What time was it 4 hours 30 minutes ago?

© www.k5learning.com

Elapsed time - whole hours

Grade 2 Time Worksheet

Draw the clock hands to show the time it will be after the number of hours given.

1.

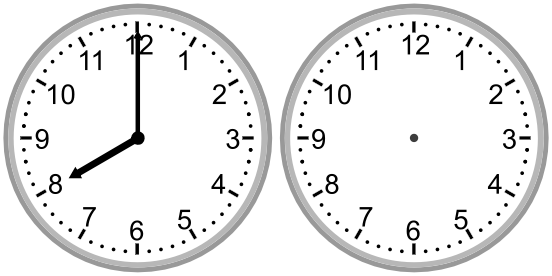

What time will it be in 3 hours?

2.

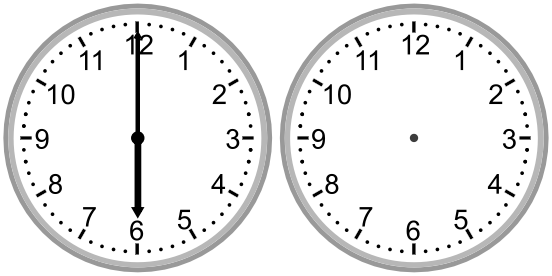

What time will it be in 3 hours?

3.

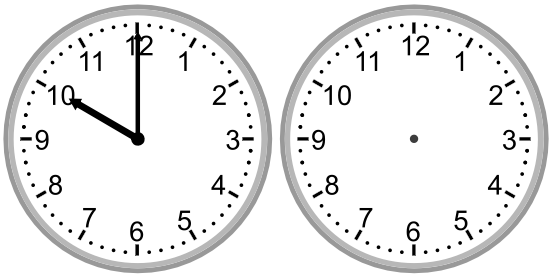

What time will it be in 1 hour?

4.

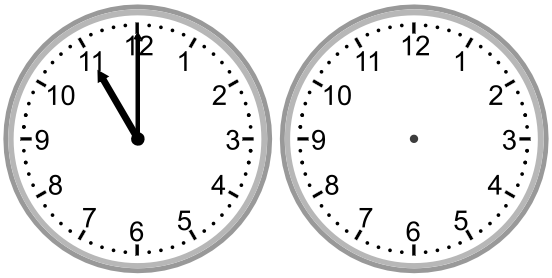

What time will it be in 4 hours?

5.

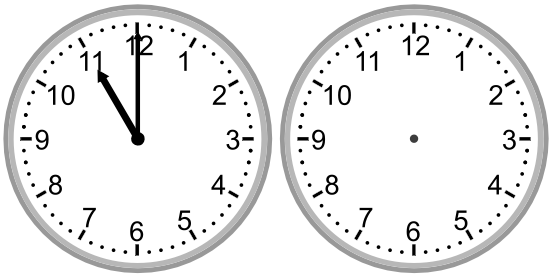

What time will it be in 5 hours?

6.

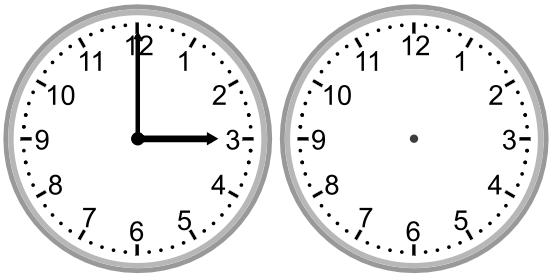

What time will it be in 5 hours?

© www.k5learning.com

Elapsed time - whole hours

Grade 2 Time Worksheet

Draw the clock hands to show the time it will be after the number of hours given.

1.

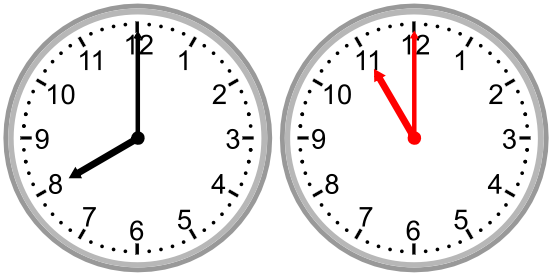

What time will it be in 3 hours?

2.

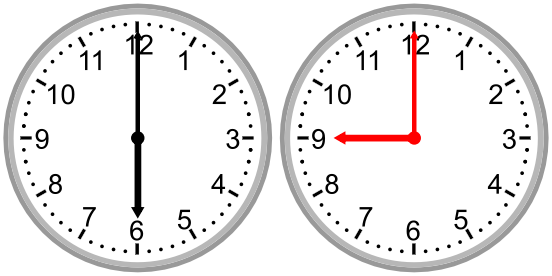

What time will it be in 3 hours?

3.

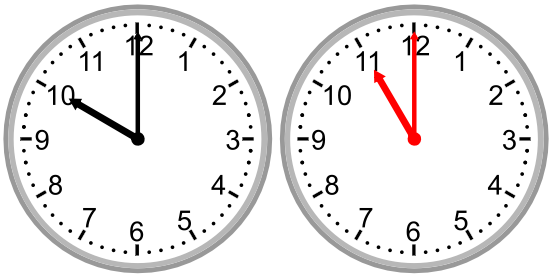

What time will it be in 1 hour?

4.

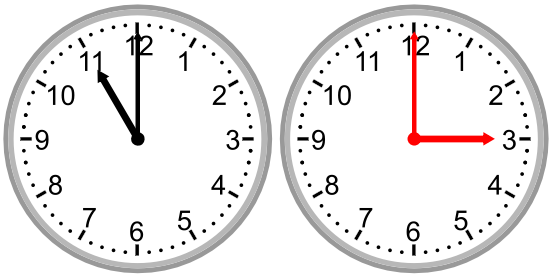

What time will it be in 4 hours?

5.

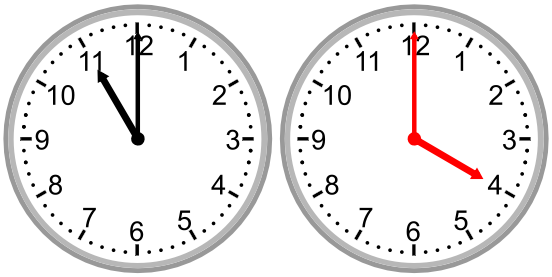

What time will it be in 5 hours?

6.

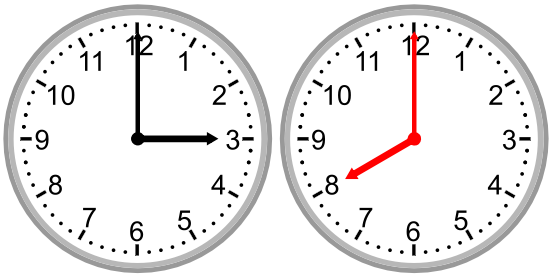

What time will it be in 5 hours?

© www.k5learning.com

Elapsed time - whole hours

Grade 2 Time Worksheet

Draw the clock hands to show the time it will be after the number of hours given.

1.

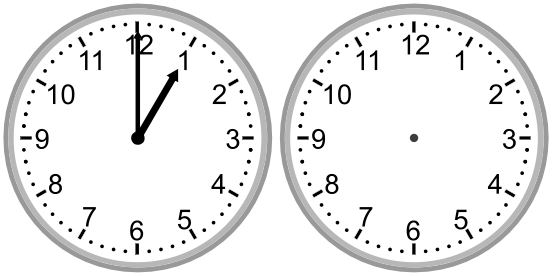

What time will it be in 3 hours?

2.

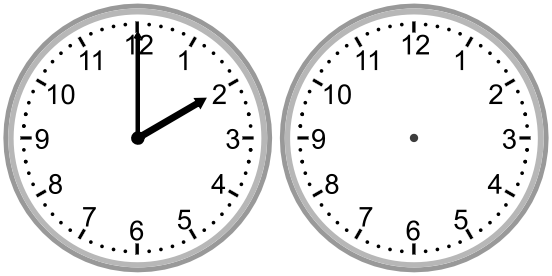

What time will it be in 5 hours?

3.

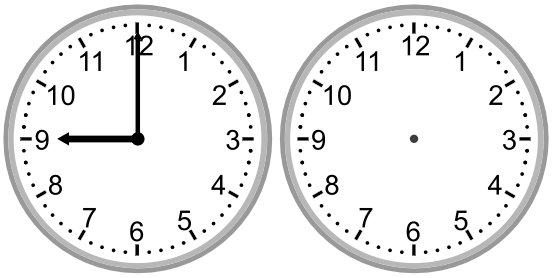

What time will it be in 5 hours?

4.

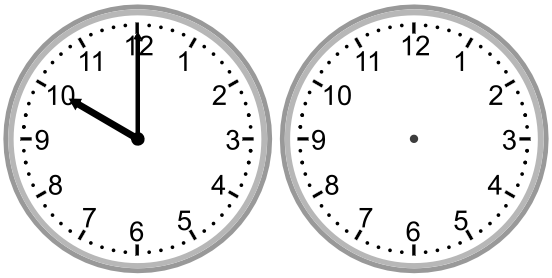

What time will it be in 4 hours?

5.

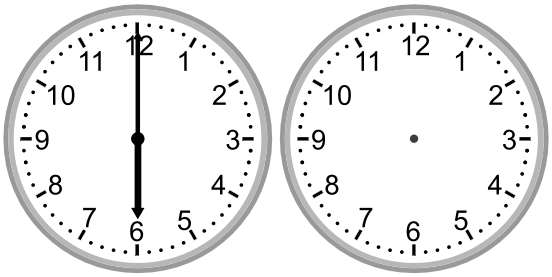

What time will it be in 5 hours?

6.

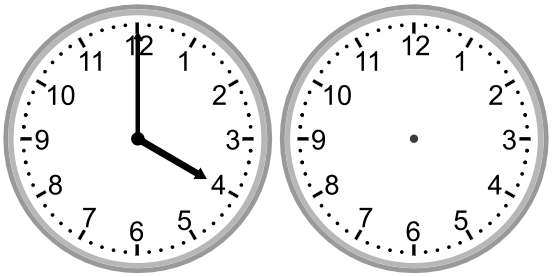

What time will it be in 3 hours?

© www.k5learning.com

Elapsed time - whole hours

Grade 2 Time Worksheet

Draw the clock hands to show the time it will be after the number of hours given.

1.

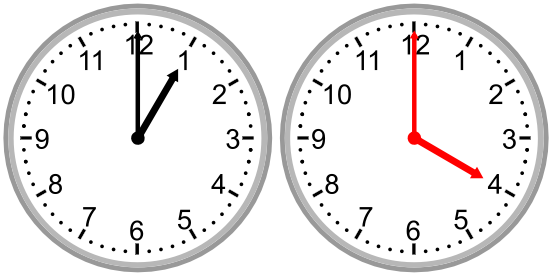

What time will it be in 3 hours?

2.

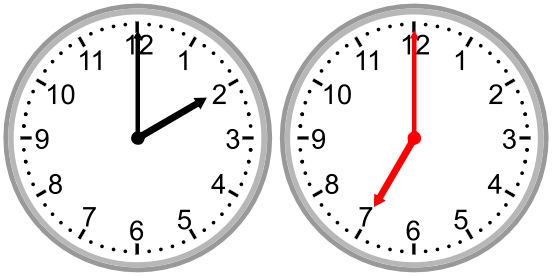

What time will it be in 5 hours?

3.

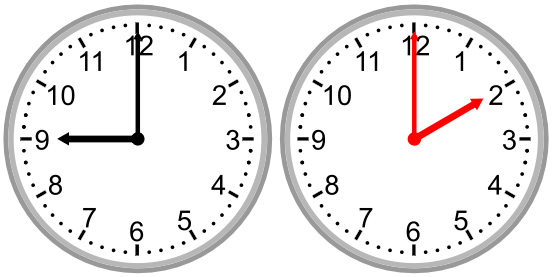

What time will it be in 5 hours?

4.

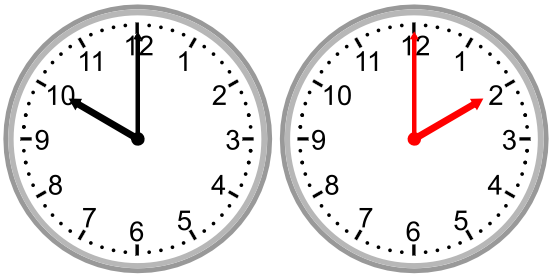

What time will it be in 4 hours?

5.

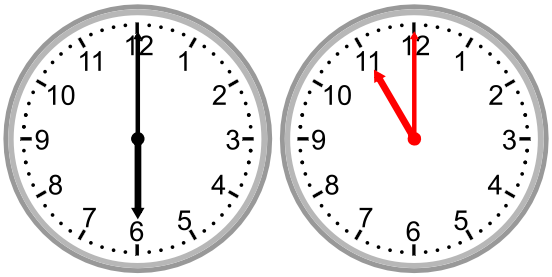

What time will it be in 5 hours?

6.

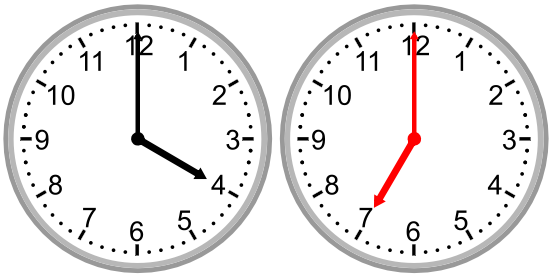

What time will it be in 3 hours?

© www.k5learning.com

Telling time - whole hours (draw the clock)

Grade 2 Time Worksheet

Draw the time shown on each clock.

1. 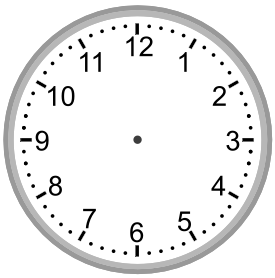

11:00

2. 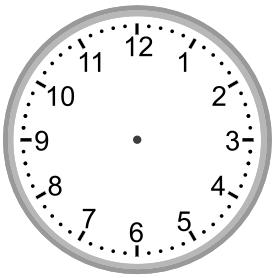

4:00

3. 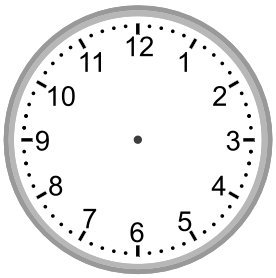

6:00

4. 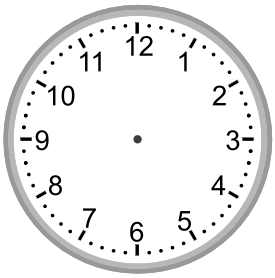

3:00

5. 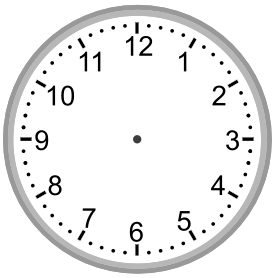

8:00

6. 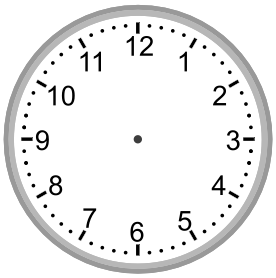

5:00

7. 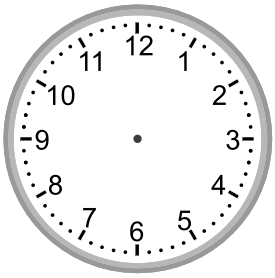

2:00

8. 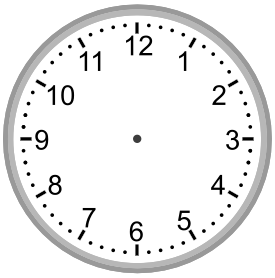

10:00

9. 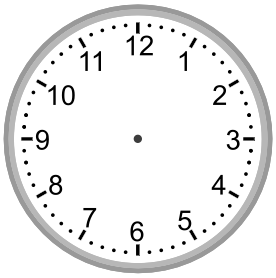

7:00

© www.k5learning.com

Telling time - whole hours (draw the clock)

Grade 2 Time Worksheet

Draw the time shown on each clock.

1.

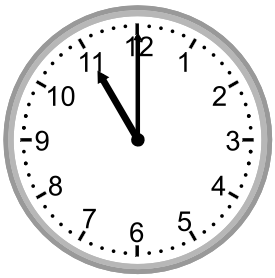

11:00

2.

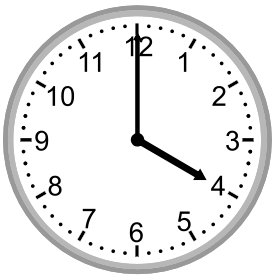

4:00

3.

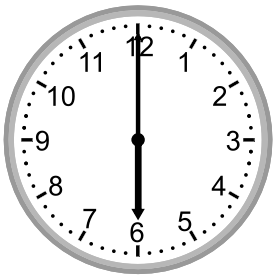

6:00

4.

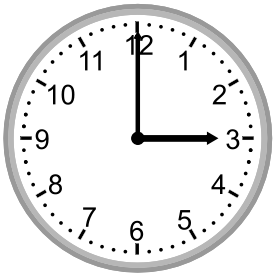

3:00

5.

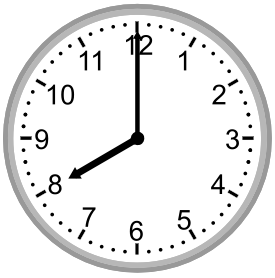

8:00

6.

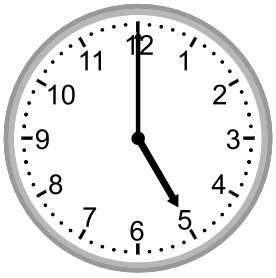

5:00

7.

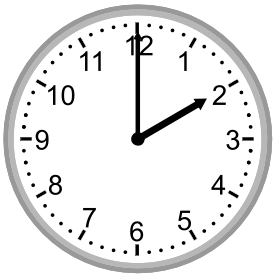

2:00

8.

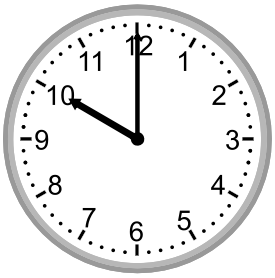

10:00

9.

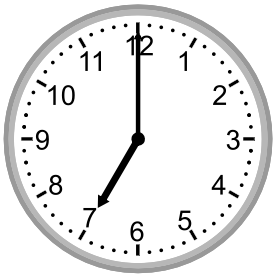

7:00

© www.k5learning.com

Telling time - whole hours (draw the clock)

Grade 2 Time Worksheet

Draw the time shown on each clock.

1.

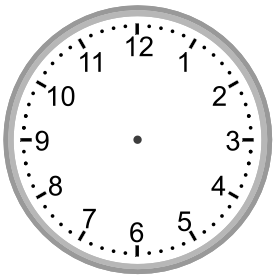

4:00

2.

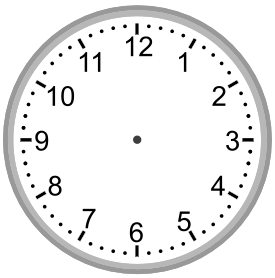

7:00

3.

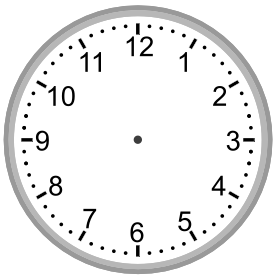

8:00

4.

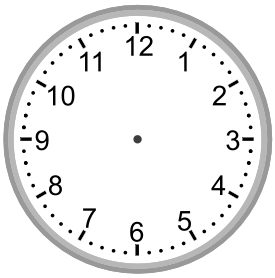

5:00

5.

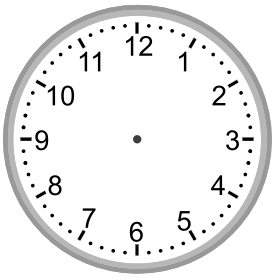

2:00

6.

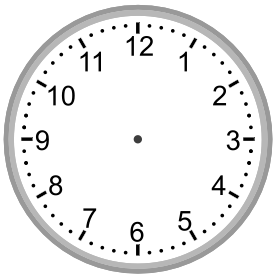

6:00

7.

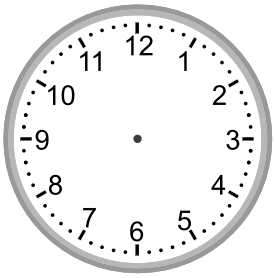

10:00

8.

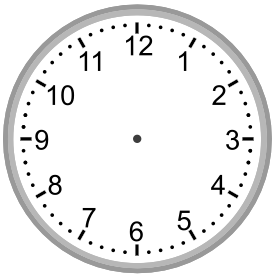

1:00

9.

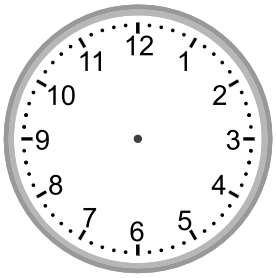

3:00

© www.k5learning.com

Telling time - whole hours (draw the clock)

Grade 2 Time Worksheet

Draw the time shown on each clock.

1.

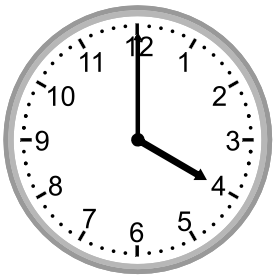

4:00

2.

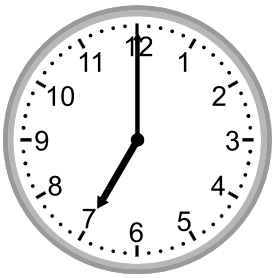

7:00

3.

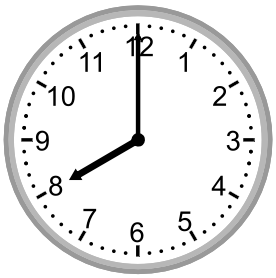

8:00

4.

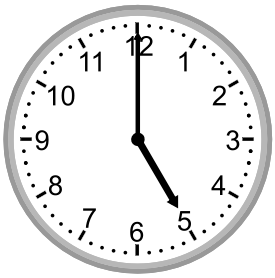

5:00

5.

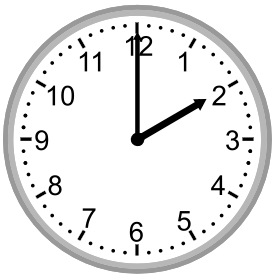

2:00

6.

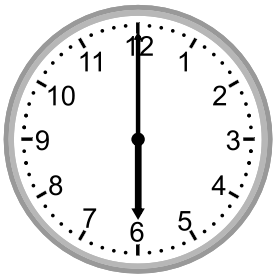

6:00

7.

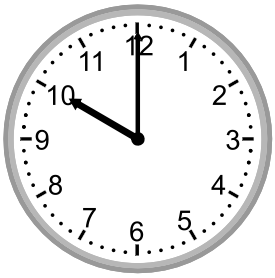

10:00

8.

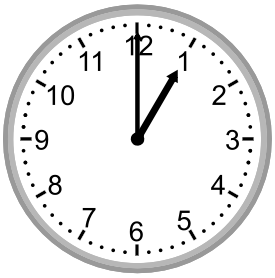

1:00

9.

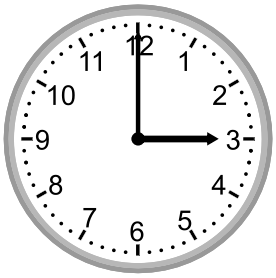

3:00

© www.k5learning.com

Telling time - whole hours

Grade 2 Time Worksheet

Write the time below each clock.

1.

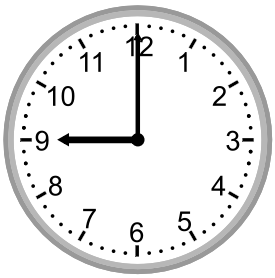

2.

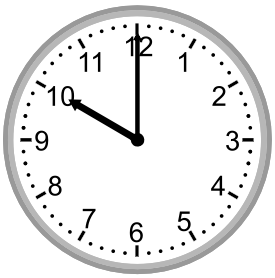

3.

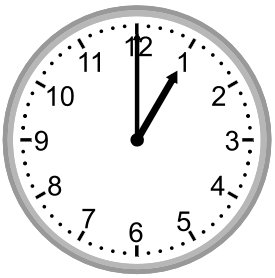

4.

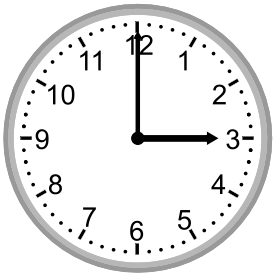

5.

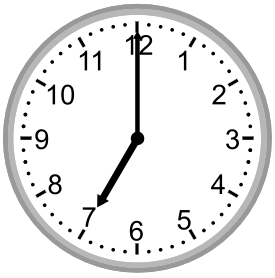

6.

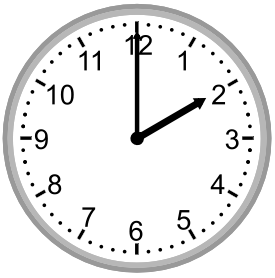

7.

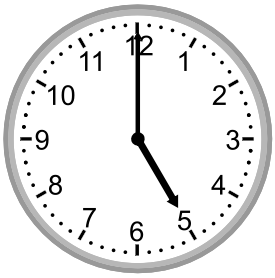

8.

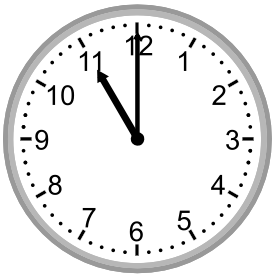

9.

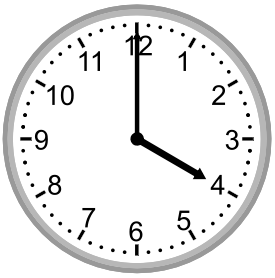

© www.k5learning.com

Telling time - whole hours

Grade 2 Time Worksheet

Write the time below each clock.

1. 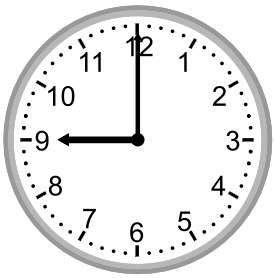

9:00

2. 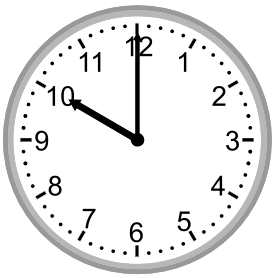

10:00

3. 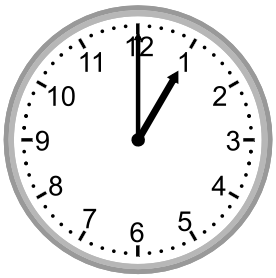

1:00

4. 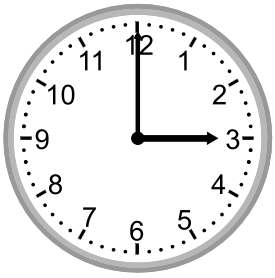

3:00

5. 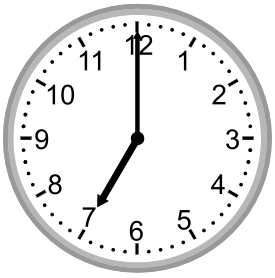

7:00

6. 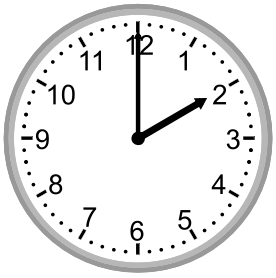

2:00

7. 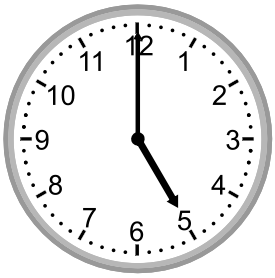

5:00

8. 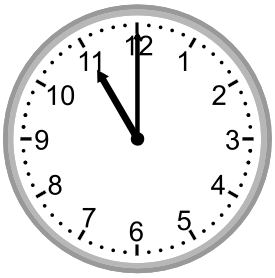

11:00

9. 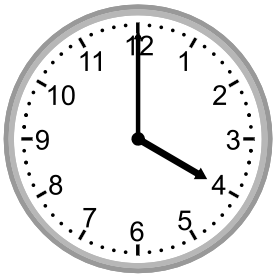

4:00

© www.k5learning.com

Telling time - whole hours

Grade 2 Time Worksheet

Write the time below each clock.

1. 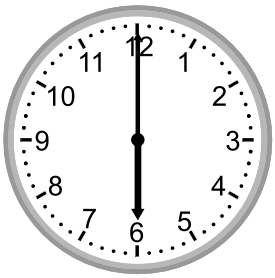

2. 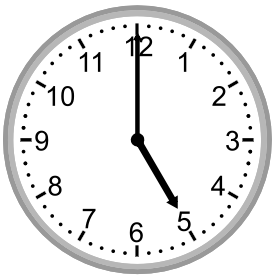

3. 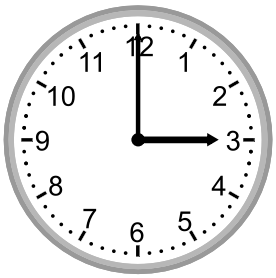

4. 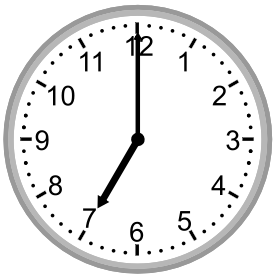

5. 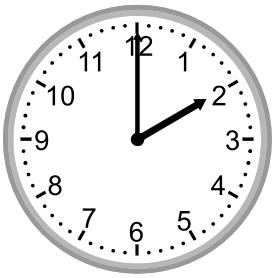

6. 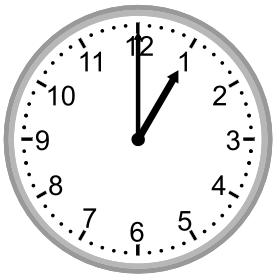

7. 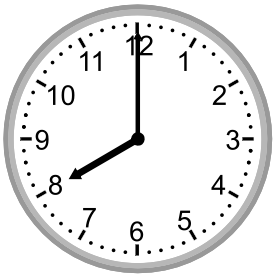

8. 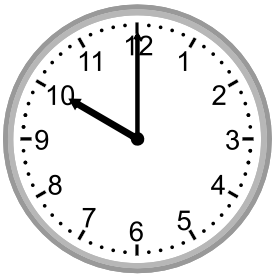

9. 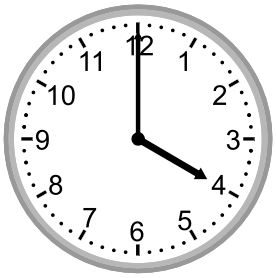

© www.k5learning.com

Telling time - whole hours

Grade 2 Time Worksheet

Write the time below each clock.

1. 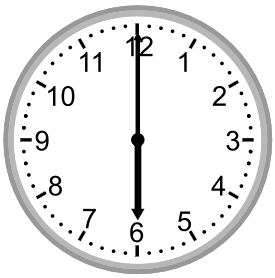

6:00

2. 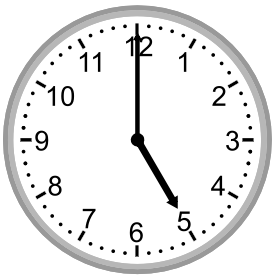

5:00

3. 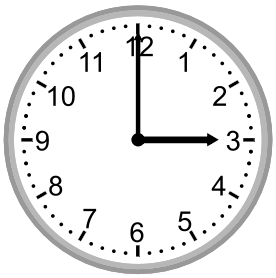

3:00

4. 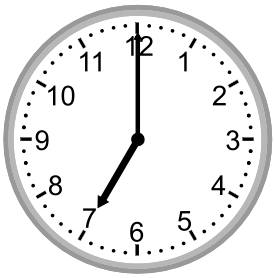

7:00

5. 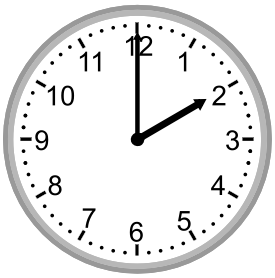

2:00

6. 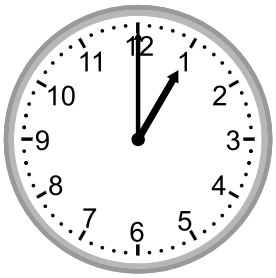

1:00

7. 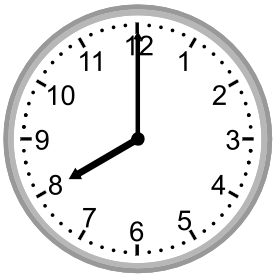

8:00

8. 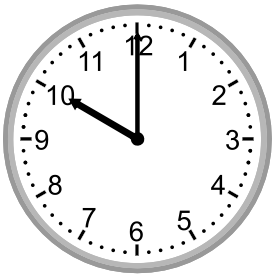

10:00

9. 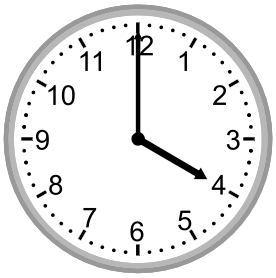

4:00

© www.k5learning.com